Introduce weight and mass

1 Complete the sentences. Use the word banks to help you.

a

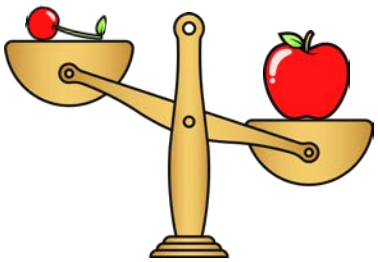

apple

cherry

The _____ is heavier than the _____.

The _____ is lighter than the _____.

b

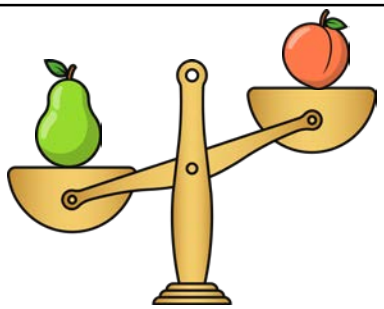

pear

peach

The _____ is heavier than the _____.

The _____ is lighter than the _____.

c

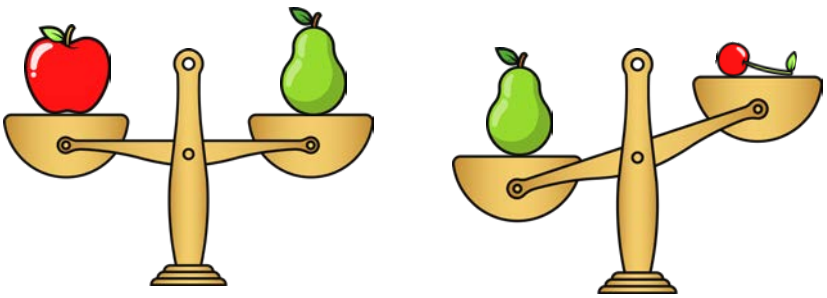

apple

cherry

pear

The _____ is heavier than the _____.

The _____ is lighter than the _____.

The _____ is equal to the _____.

© Primary Stars Education

Introduce weight and mass

1 Complete the sentences. Use the word banks to help you.

a

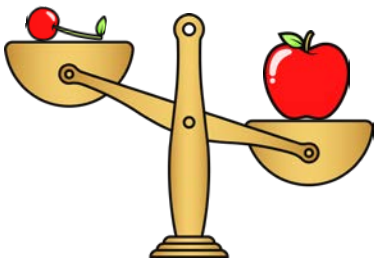

apple
cherry

The _____ is heavier than the _____.

The _____ is lighter than the _____.

b

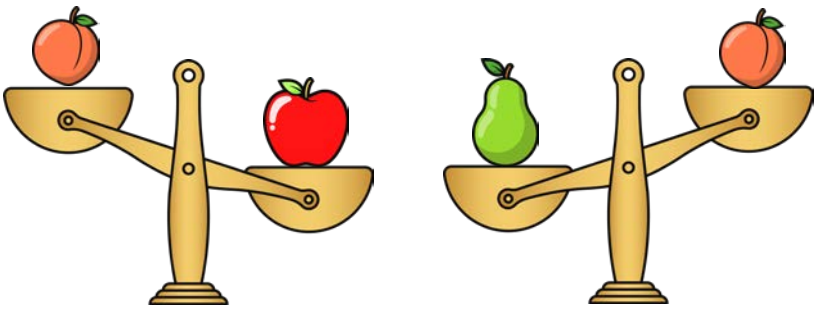

pear
peach
apple

The _____ is heavier than the _____.

The _____ is lighter than the _____.

The _____ is heavier than the _____.

The _____ is lighter than the _____.

c

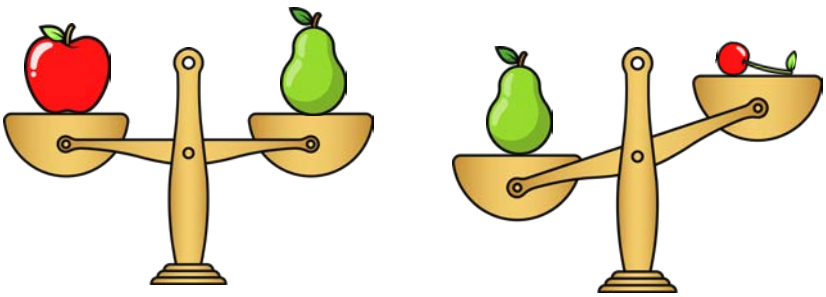

apple
cherry
pear

The _____ is heavier than the _____.

The _____ is lighter than the _____.

The _____ is equal to the _____.

© Primary Stars Education

Introduce weight and mass

1 Complete the sentences. Use the word banks to help you.

a

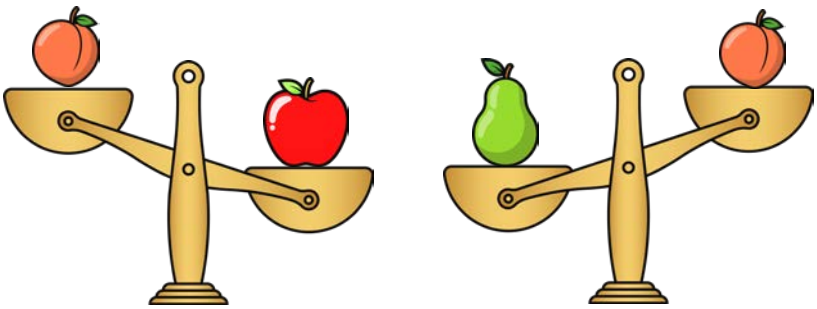

pear
peach
apple

The _____ is heavier than the _____.

The _____ is lighter than the _____.

The _____ is heavier than the _____.

The _____ is lighter than the _____.

b

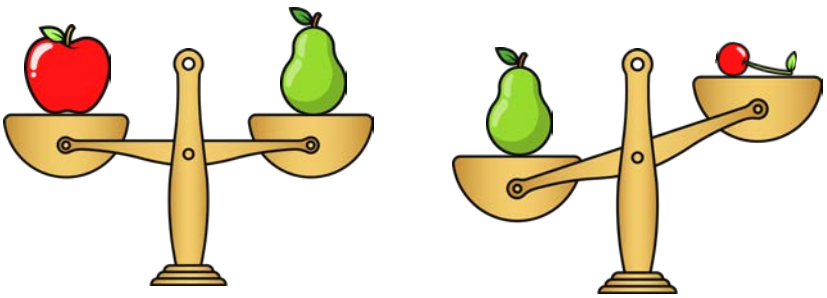

apple
cherry
pear

The _____ is heavier than the _____.

The _____ is lighter than the _____.

The _____ is equal to the _____.

c

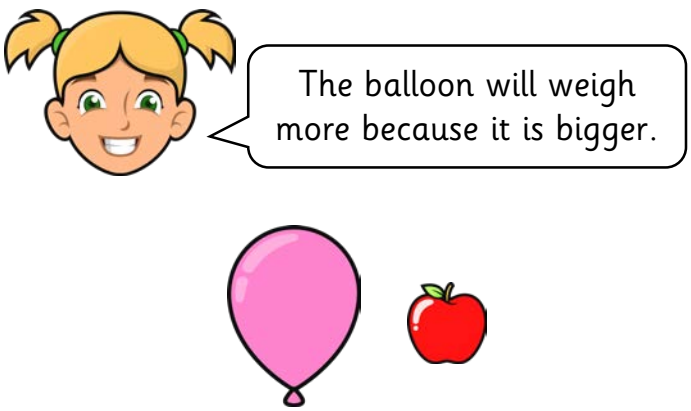

Is Kat correct? _____

How do you know?

_____

_____

_____

© Primary Stars Education

Answers - Introduce weight and mass

1 Complete the sentences. Use the word banks to help you.

a

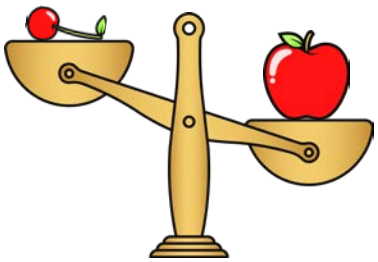

apple
cherry

The apple is heavier than the cherry.

The cherry is lighter than the apple.

b

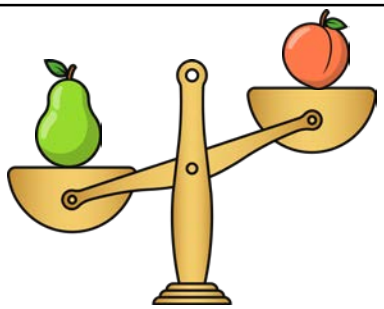

pear
peach

The pear is heavier than the peach.

The peach is lighter than the pear.

c

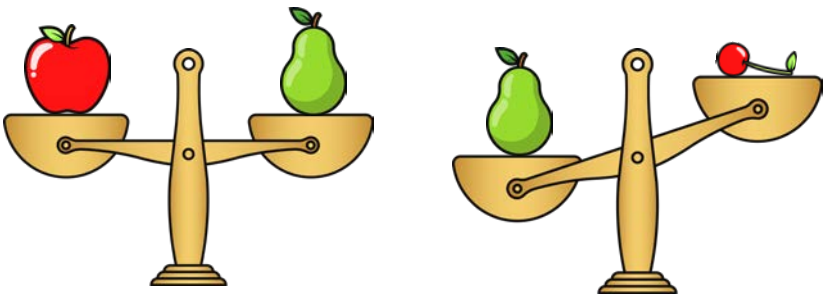

apple
cherry
pear

The pear is heavier than the cherry.

The cherry is lighter than the pear.

The apple is equal to the pear.

© Primary Stars Education

Answers - Introduce weight and mass

1 Complete the sentences. Use the word banks to help you.

a

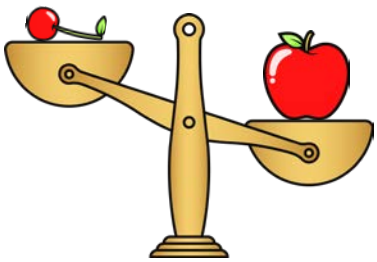

apple
cherry

The apple is heavier than the cherry.

The cherry is lighter than the apple.

b

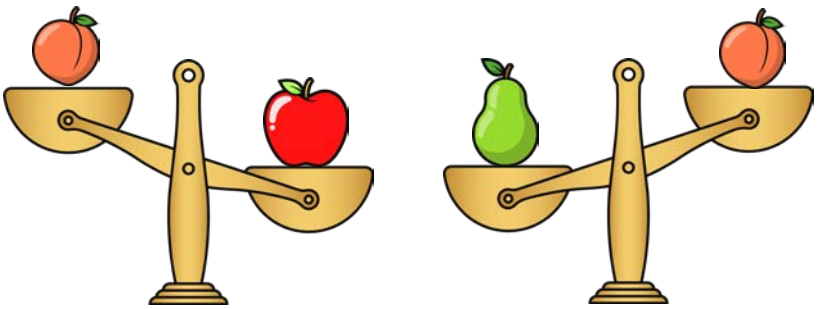

pear
peach
apple

The apple is heavier than the peach.

The peach is lighter than the apple.

The pear is heavier than the peach.

The peach is lighter than the pear.

c

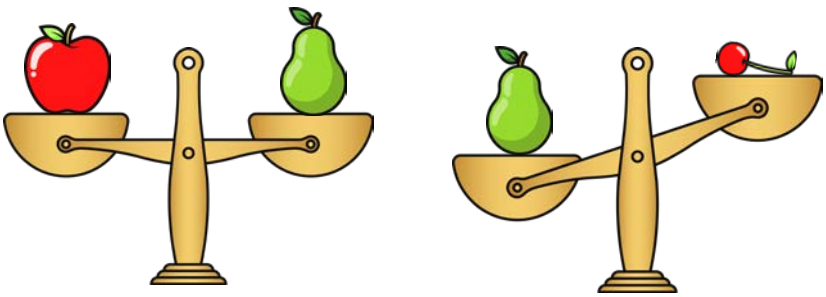

apple
cherry
pear

The pear is heavier than the cherry.

The cherry is lighter than the pear.

The apple is equal to the pear.

© Primary Stars Education

Answers - Introduce weight and mass

1 Complete the sentences. Use the word banks to help you.

a

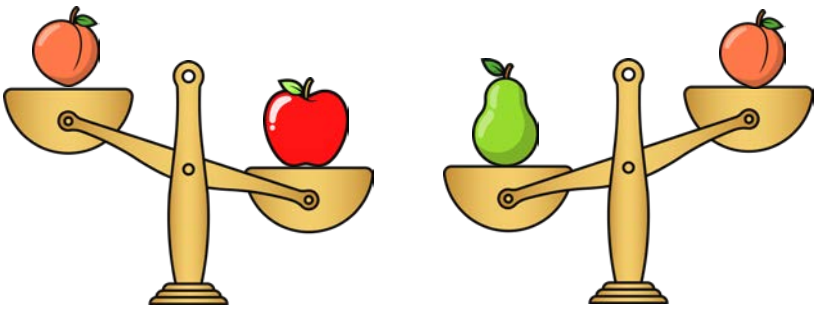

pear
peach
apple

The apple is heavier than the peach.

The peach is lighter than the apple.

The pear is heavier than the peach.

The peach is lighter than the pear.

b

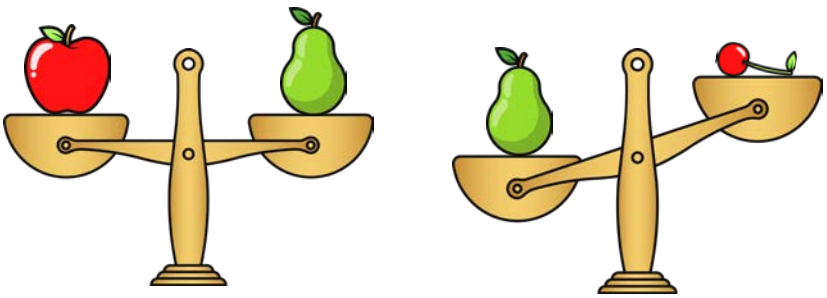

apple
cherry
pear

The pear is heavier than the cherry.

The cherry is lighter than the pear.

The apple is equal to the pear.

c

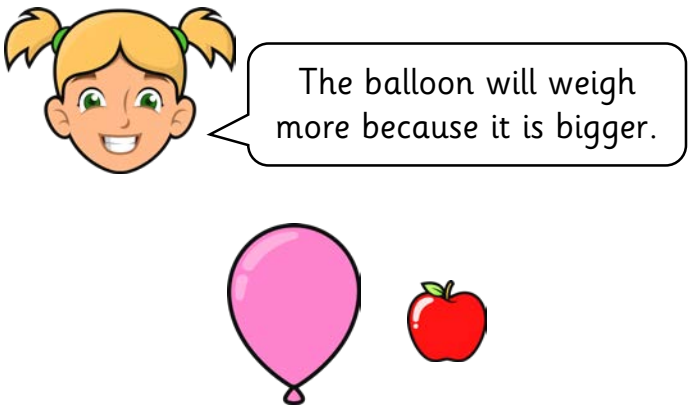

Is Kat correct? No

How do you know?

Even though the balloon is larger the apple is heavier.

© Primary Stars Education