Pizza Ingredient Fractions

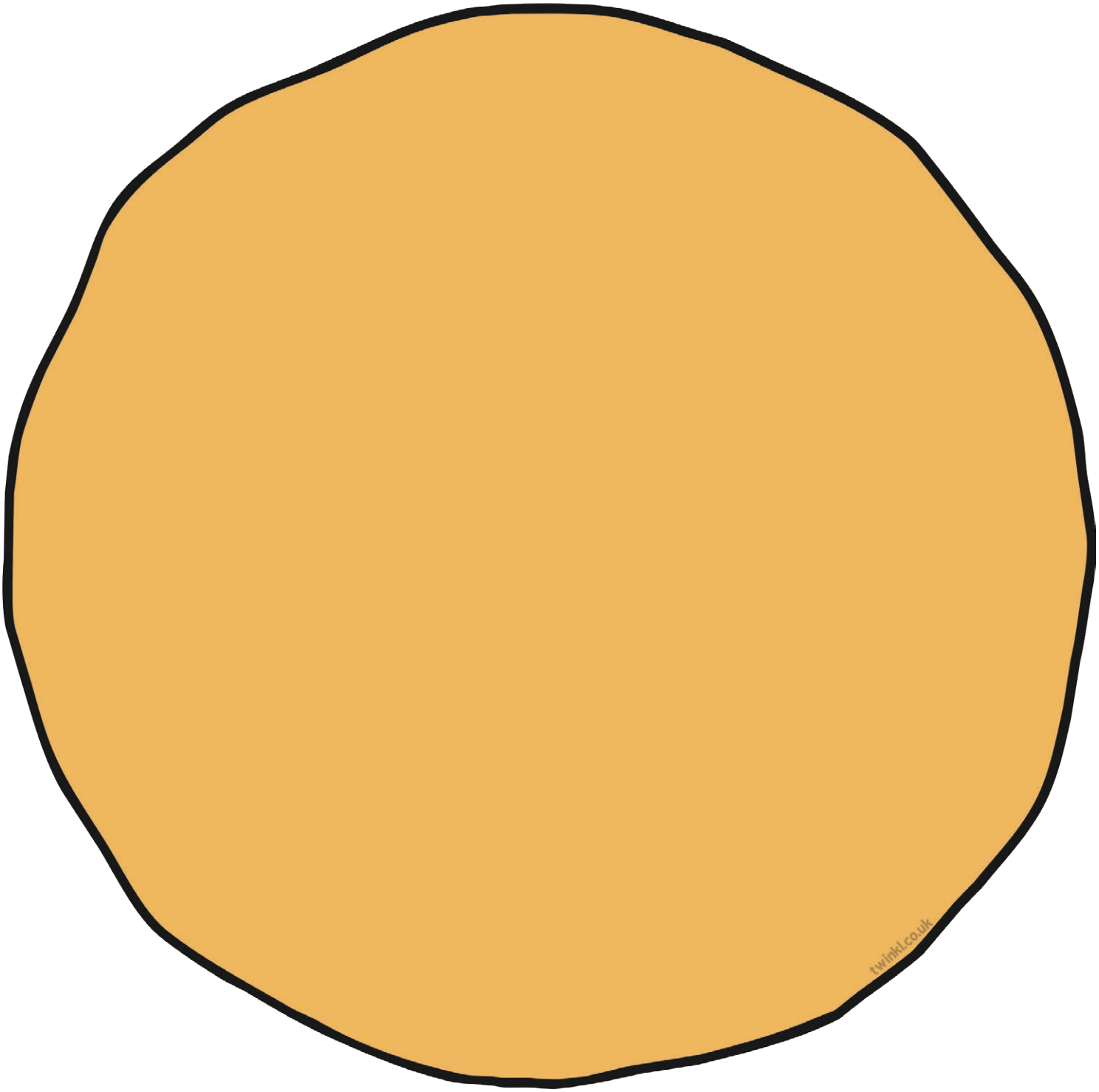

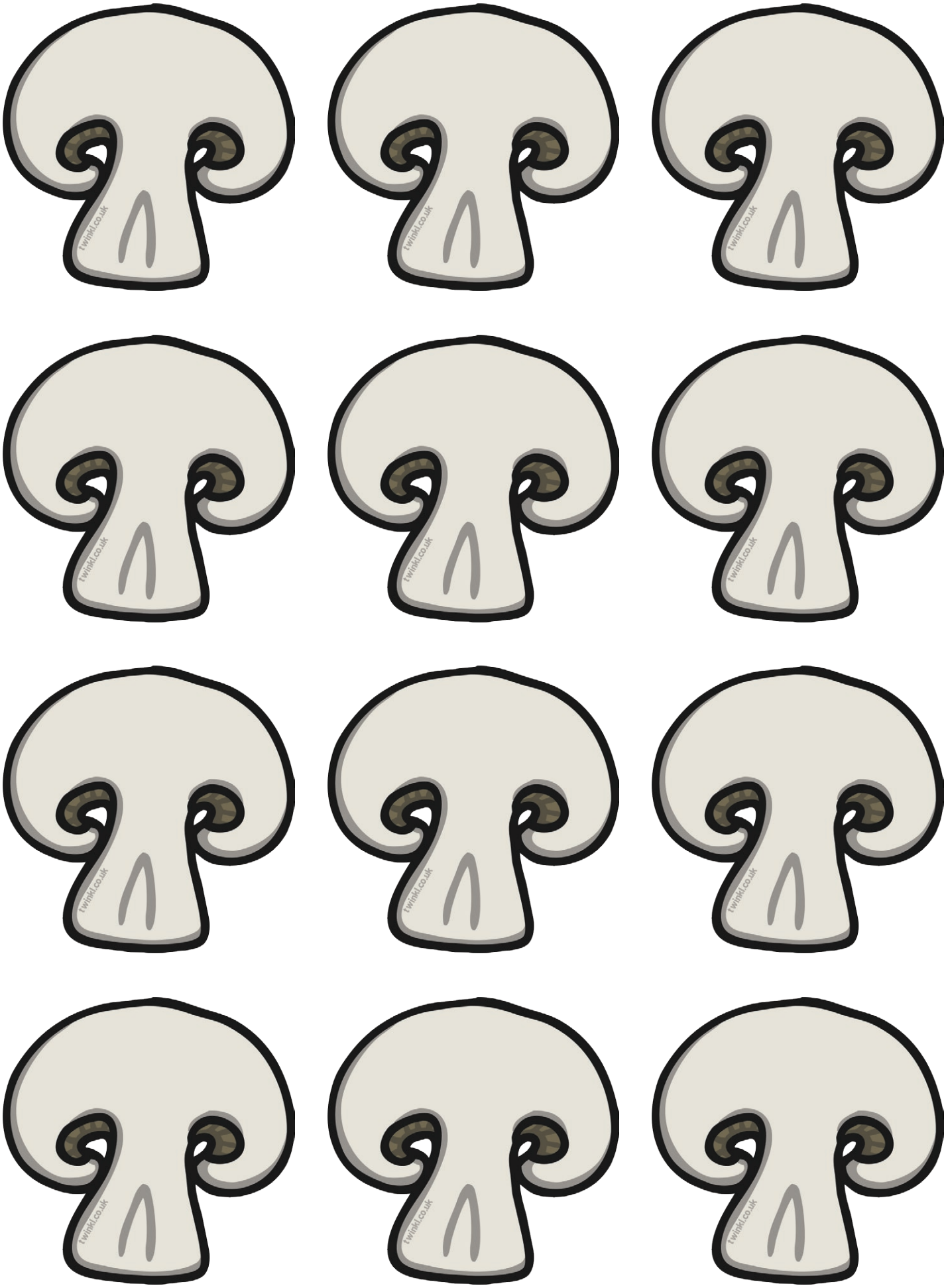
twinkl.co.uk

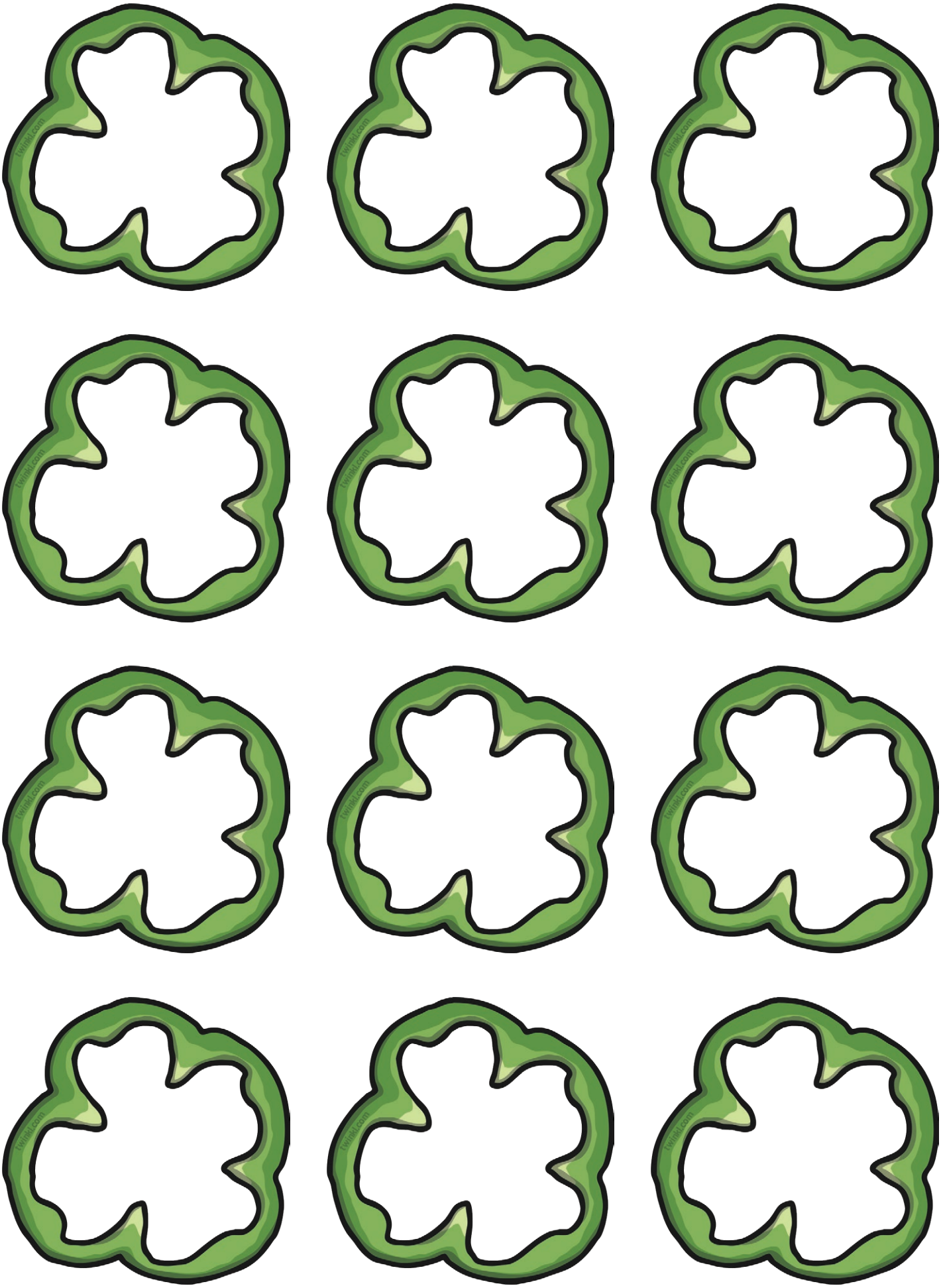

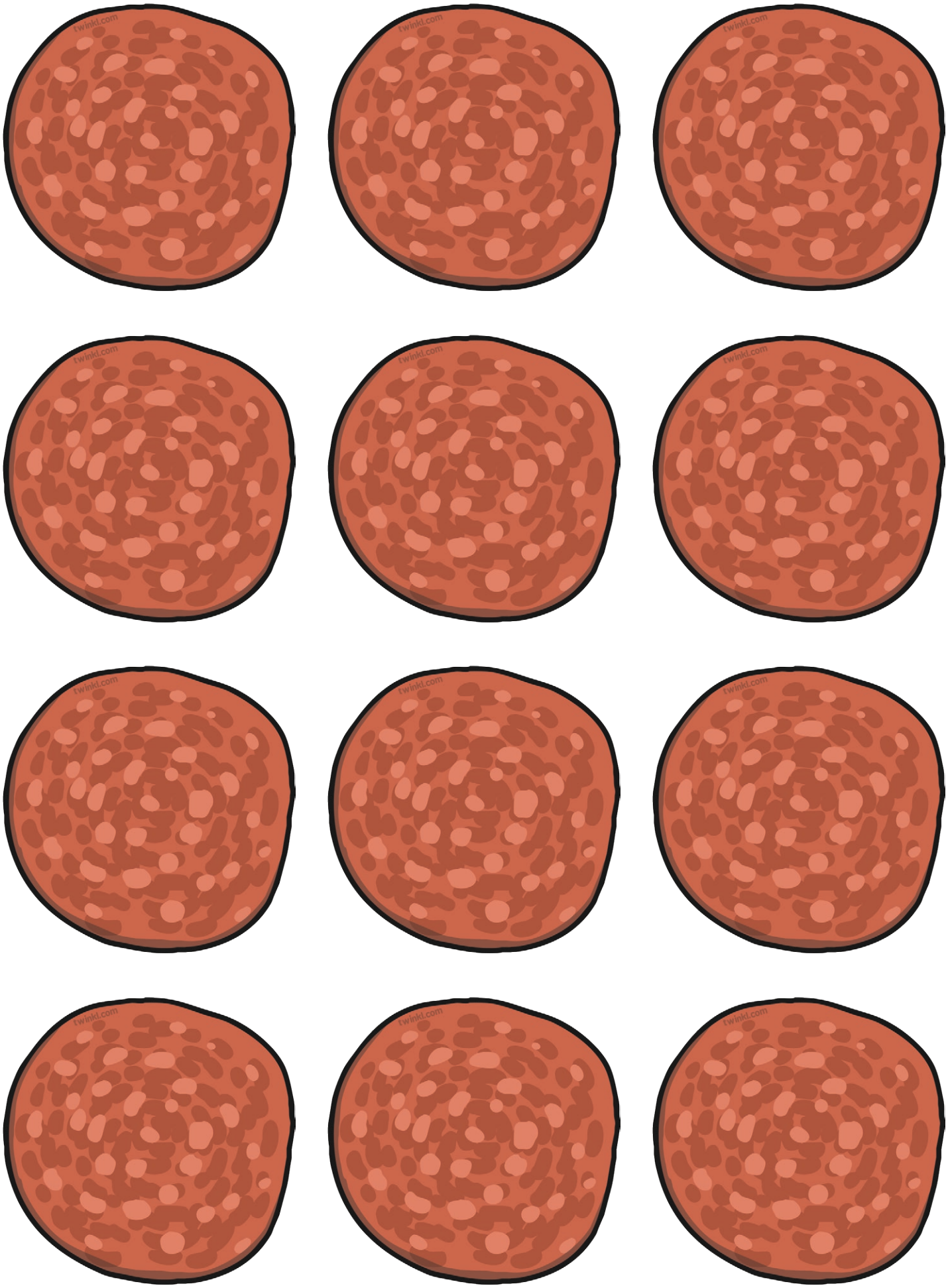

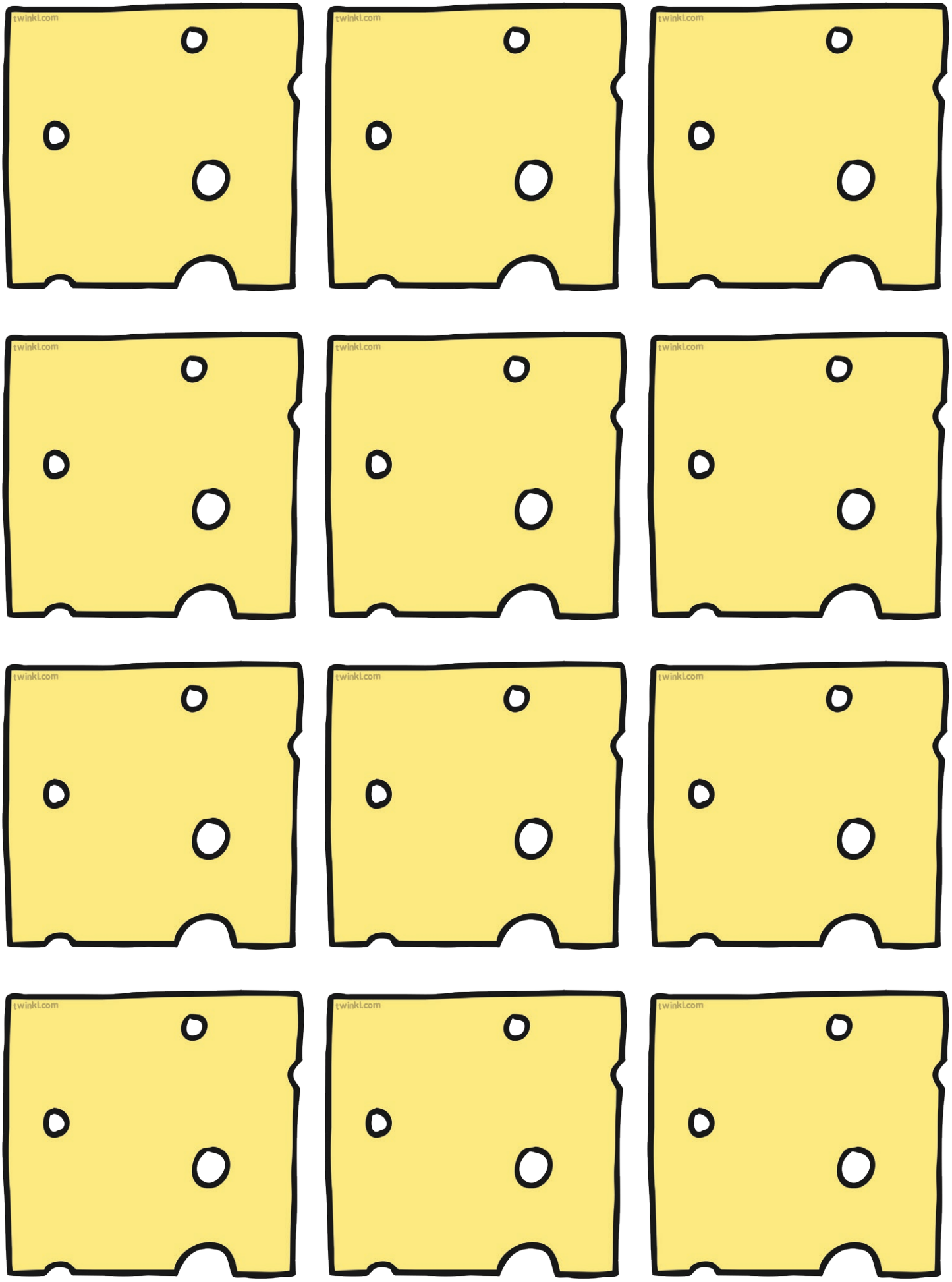
twinkl.com

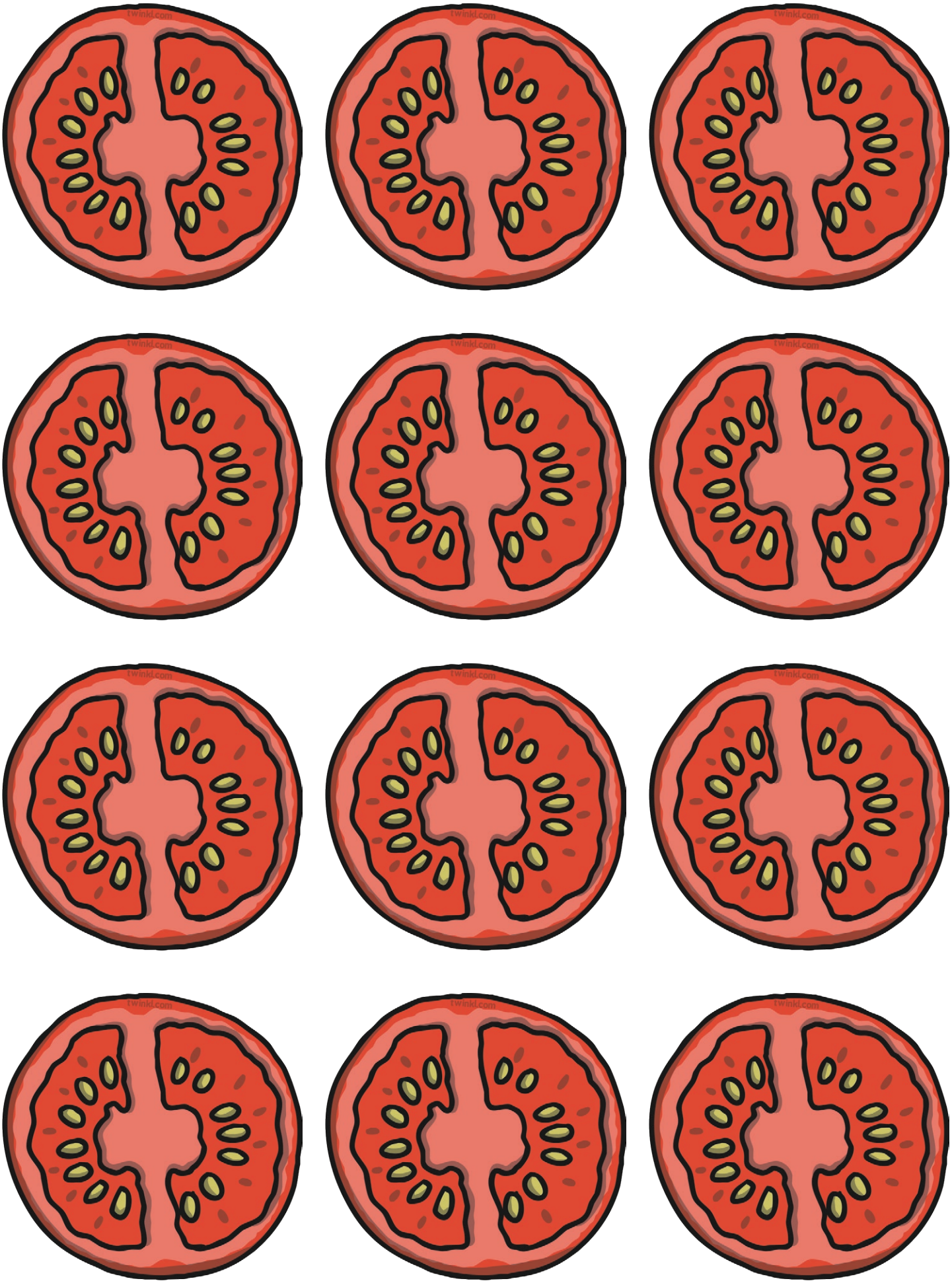

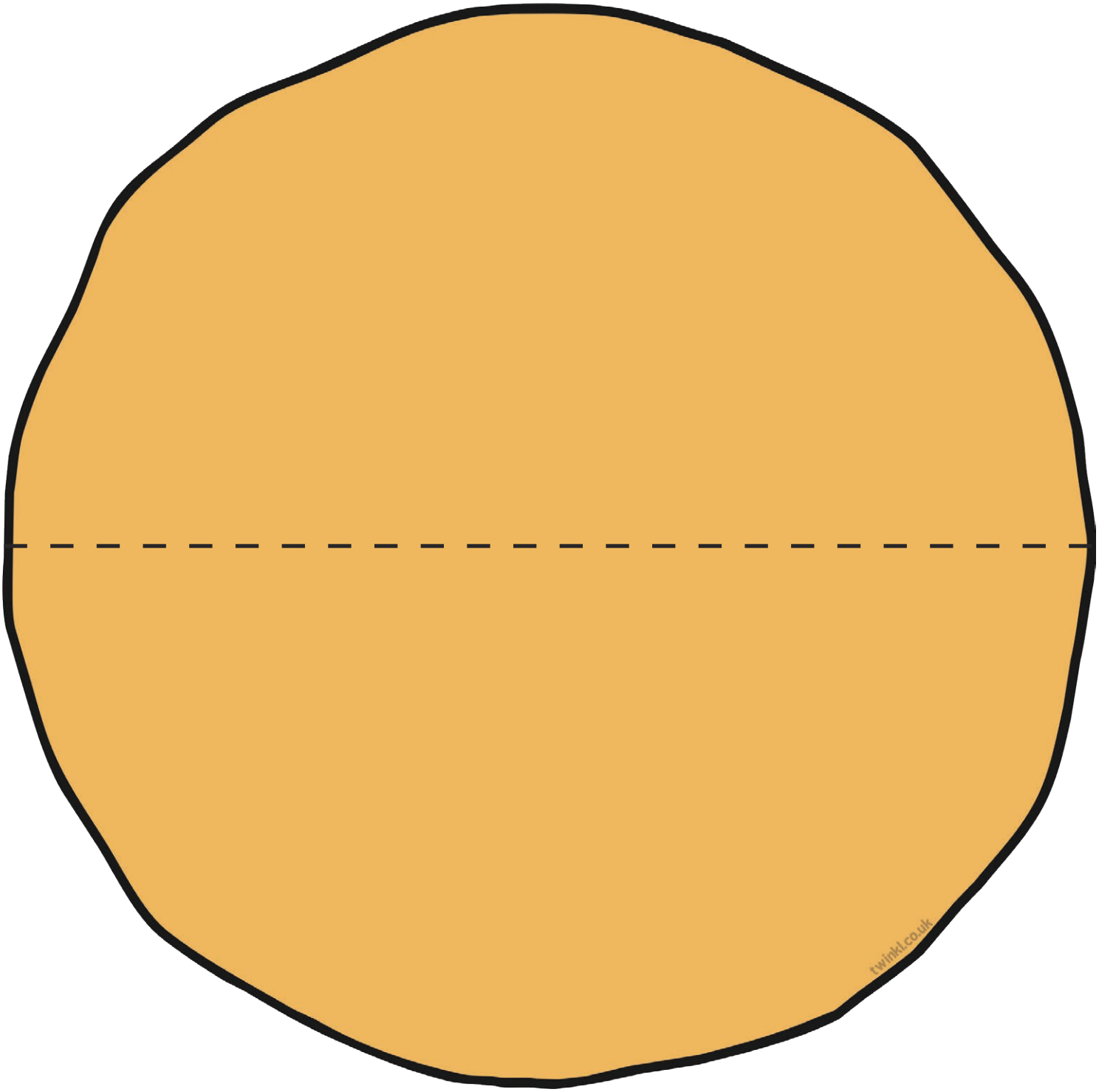
twinkl.co.uk

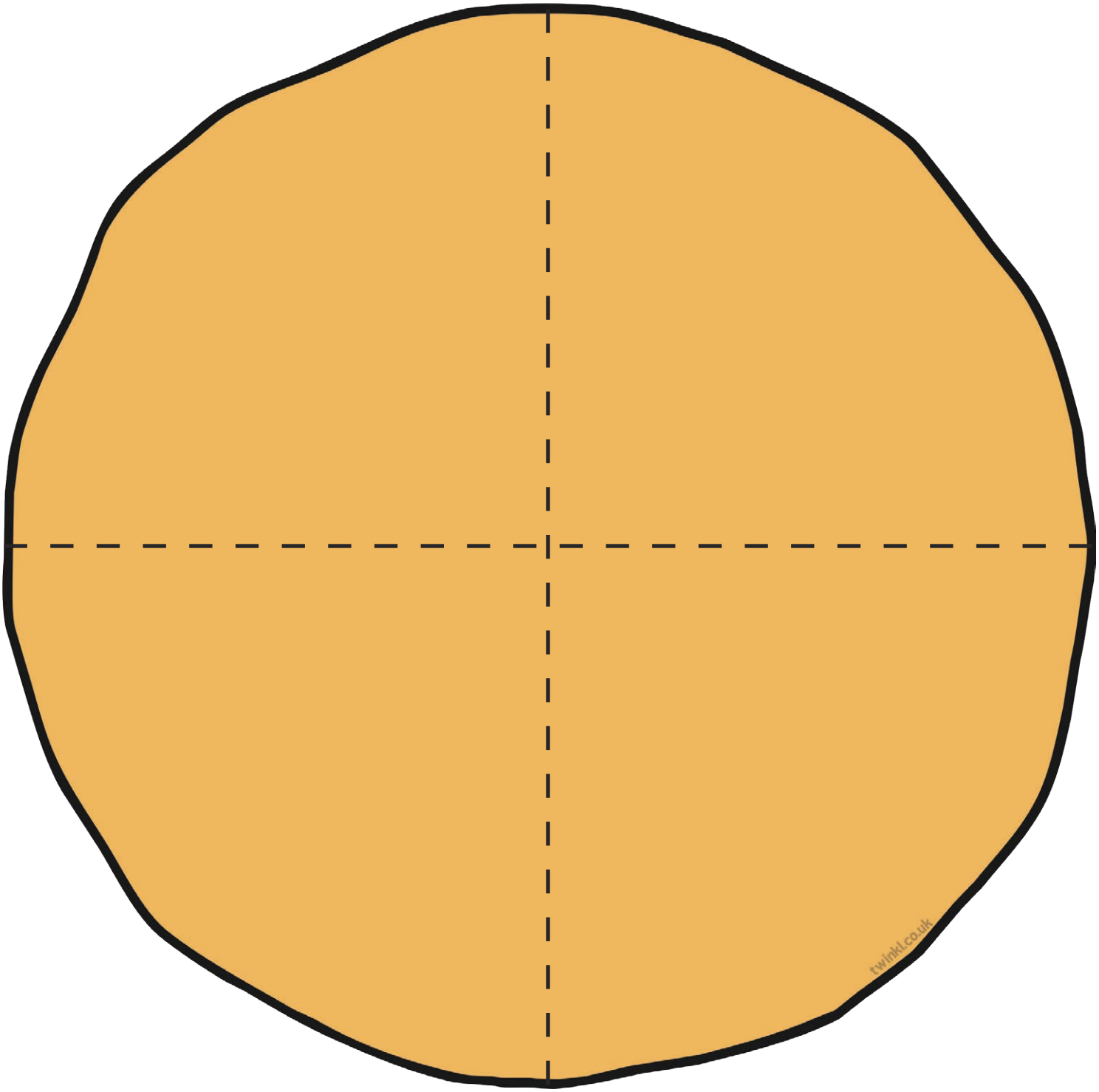
twinkl.co.uk

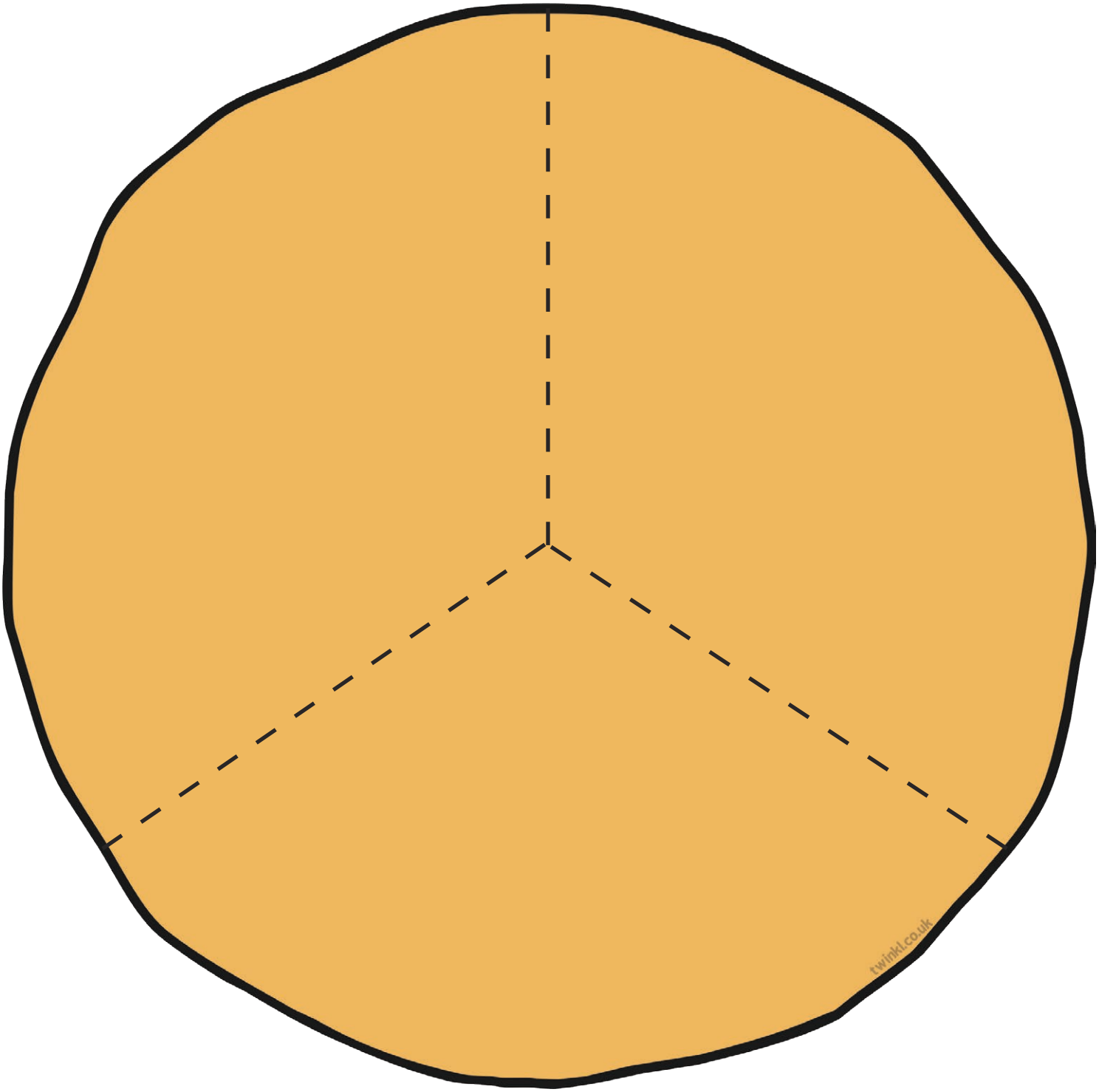
twinkl.co.uk

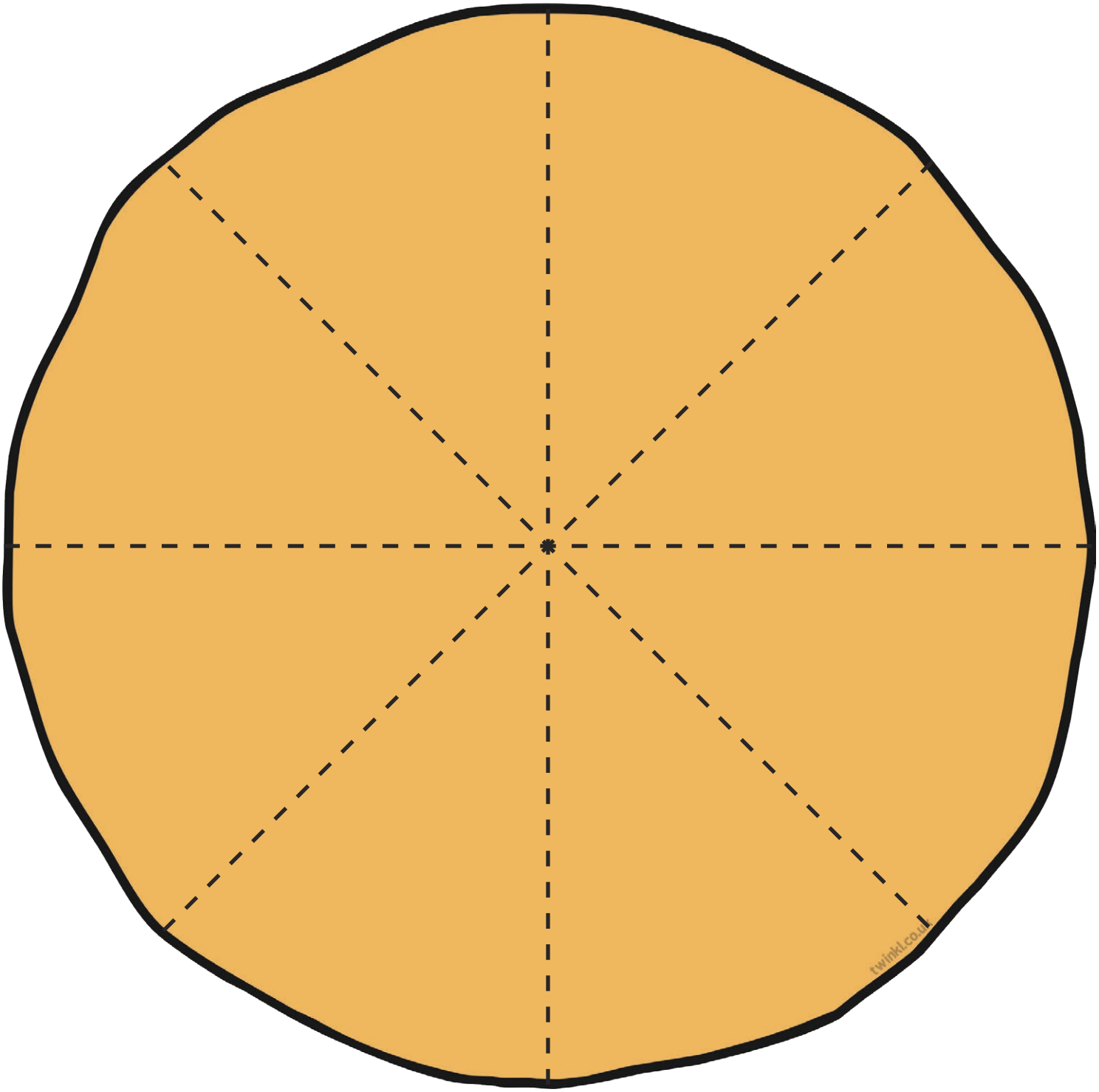
twinkl.co.uk

Can You Make a Pizza With:

1.

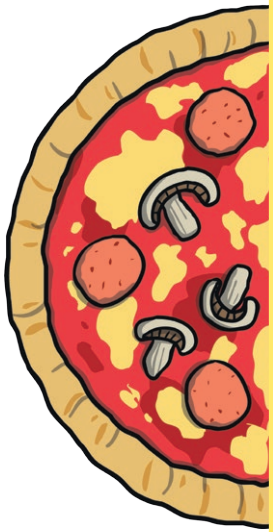

Can you make a pizza with $\frac{1}{2}$ cheese and $\frac{1}{2}$ tomato?

twinkl.com

Can You Make a Pizza With:

2.

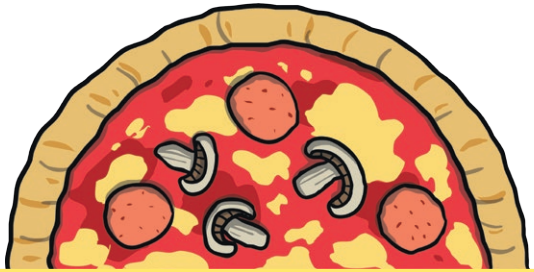

Can you make a pizza with $\frac{1}{2}$ mushrooms and $\frac{1}{2}$ pepperoni?

twinkl.com

Can You Make a Pizza With:

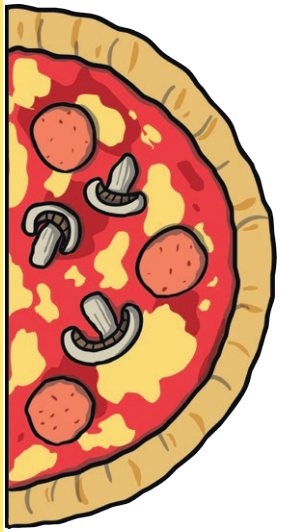

3. Can you make a pizza with $\frac{1}{4}$ cheese, $\frac{1}{4}$ mushrooms and $\frac{1}{2}$ pepperoni?

twinkl.com

Can You Make a Pizza With:

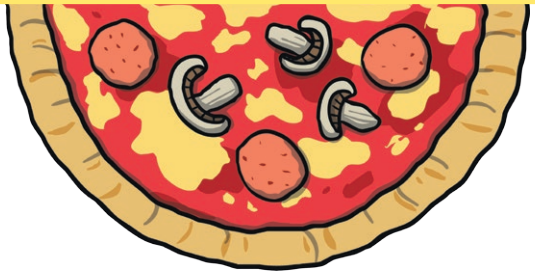

4. Can you make a pizza with $\frac{1}{4}$ cheese, $\frac{1}{2}$ peppers and $\frac{1}{4}$ tomato?

twinkl.com

Can You Make a Pizza With:

5.

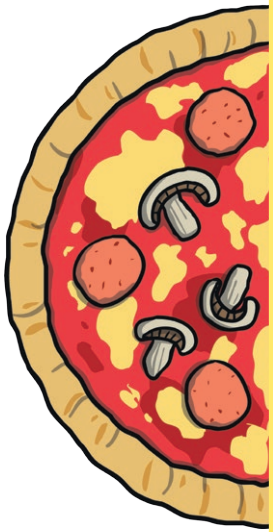

Can you make a pizza with $\frac{1}{4}$ tomato, $\frac{1}{4}$ cheese, $\frac{1}{4}$ pepperoni $\frac{1}{4}$ and peppers?

twinkl.com

Can You Make a Pizza With:

6.

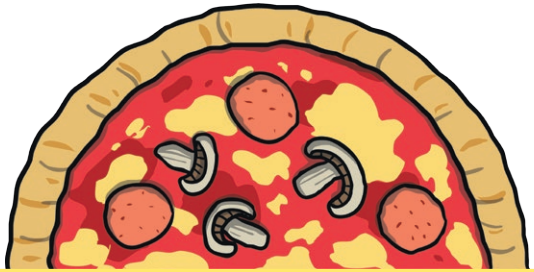

Can you make a pizza with $\frac{1}{2}$ cheese, $\frac{1}{4}$ mushroom and $\frac{1}{4}$ peppers?

twinkl.com

Can You Make a Pizza With:

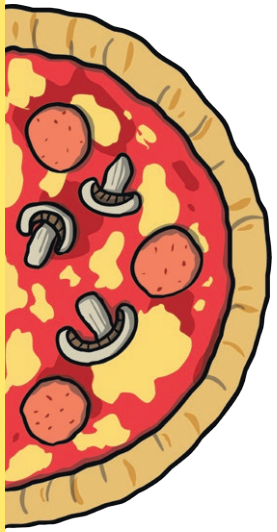

7. Can you make a pizza with $\frac{1}{3}$ peppers and $\frac{2}{3}$ tomato?

twinkl.com

Can You Make a Pizza With:

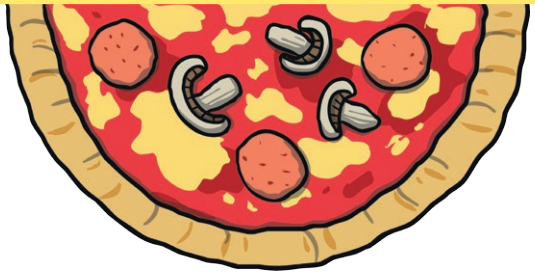

8. Can you make a pizza with $\frac{1}{3}$ mushroom, $\frac{1}{3}$ tomato and $\frac{1}{3}$ pepperoni?

twinkl.com

Can You Make a Pizza With:

9.

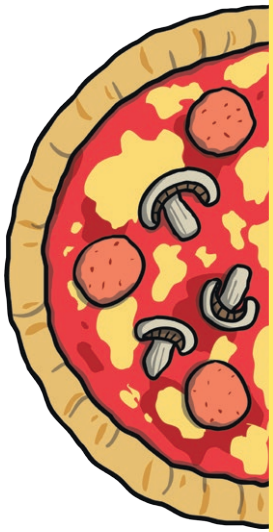

Can you make a pizza with $\frac{3}{8}$ peppers and $\frac{5}{8}$ tomato?

twinkl.com

Can You Make a Pizza With:

10.

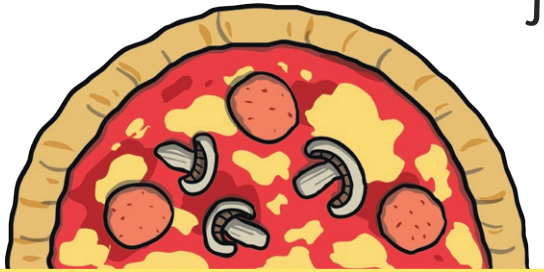

Can you make a pizza with $\frac{1}{8}$ just cheese, $\frac{1}{8}$ cheese and tomato, $\frac{1}{8}$ mushroom and pepper, just tomato and $\frac{1}{4}$ peppers?

twinkl.com

Can You Make a Pizza With:

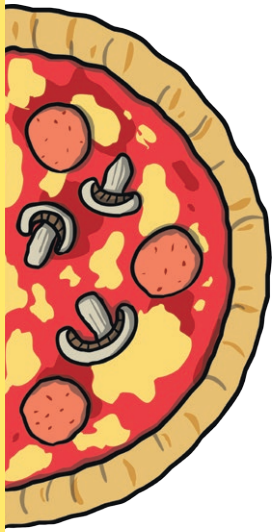

11. Can you make a pizza with $\frac{1}{8}$ tomato, $\frac{1}{8}$ cheese, $\frac{1}{4}$ pepperoni $\frac{1}{2}$ and peppers?

twinkl.com

Can You Make a Pizza With:

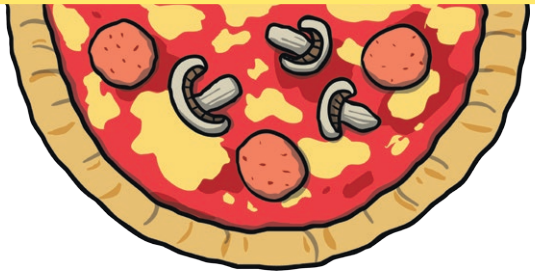

12. Can you make a pizza with $\frac{2}{8}$ mushroom, $\frac{3}{8}$ tomato and $\frac{1}{8}$ pepperoni and $\frac{1}{4}$ cheese?

twinkl.com

Can You Make a Pizza With:

13.

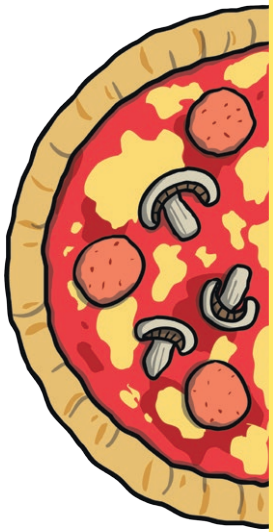

A pizza has 12 tomatoes on it. Can you divide the tomatoes equally into quarters?

twinkl.com

Can You Make a Pizza With:

14.

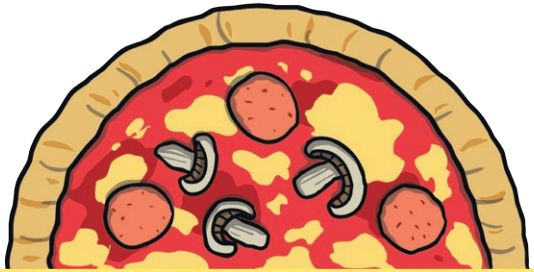

A pizza has 6 pieces of cheese on it. Can you put half on each side of the pizza?

twinkl.com

Can You Make a Pizza With:

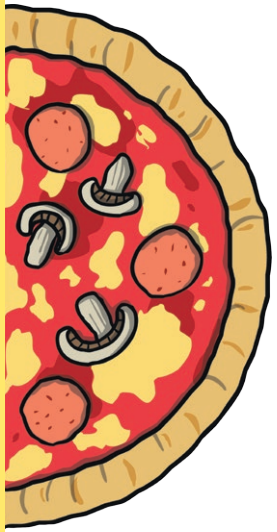

15. A pizza has 16 mushrooms on it. Can you share the mushrooms into eighths and place on the pizza?

twinkl.com

Can You Make a Pizza With:

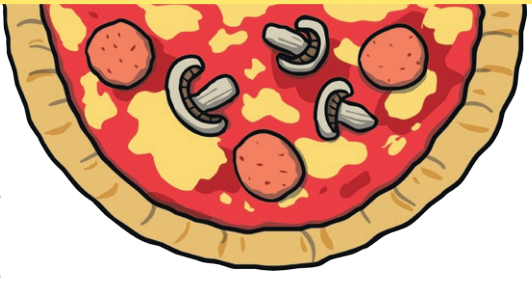

16. A pizza has 20 toppings on it. $\frac{1}{4}$ is cheese, $\frac{1}{2}$ is tomatoes and $\frac{2}{8}$ is mushrooms. Can you place the toppings on the pizza?

twinkl.com

17.

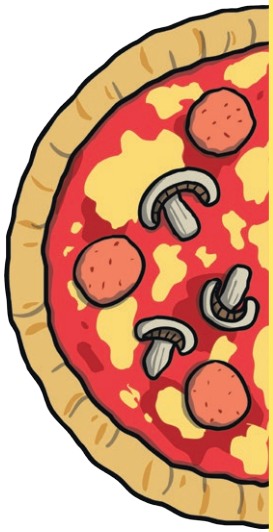

A pizza has 14 toppings on it. $\frac{1}{2}$ is pepperoni and half is pepper. Can you place the toppings on the pizza?

twinkl.com

18. A pizza has 10 pieces of pepper on it. Can you put half on each side of the pizza?

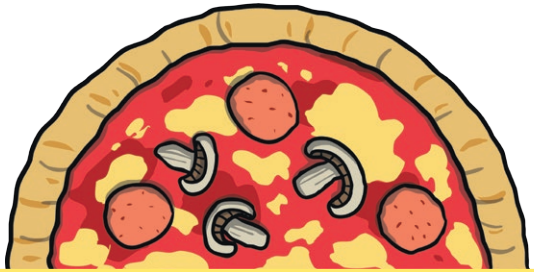

twinkl.com

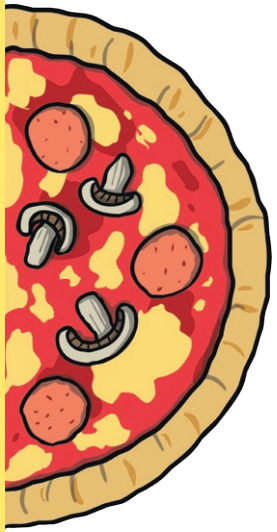

19. A pizza has 16 toppings. Can you divide the toppings into quarters and place on the pizza.

twinkl.com

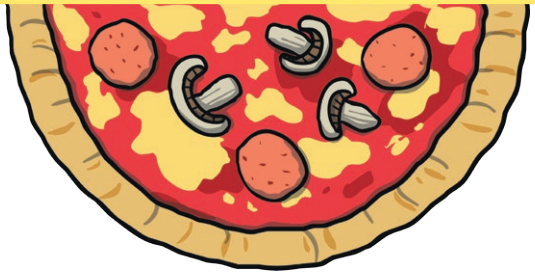

20. A pizza has 2 mushrooms, 2 pieces of pepperoni, 4 tomatoes and four pieces of cheese on it. Can you put half of the toppings on each side of the pizza?

twinkl.com