Counting in Fractions – Quarters

Count up the number line and fill in the missing fractions or whole numbers.

0	$\frac{1}{4}$	$\frac{2}{4}$	$\frac{3}{4}$	1	$1\frac{1}{4}$	1	1	2	2	2	2	3	3	3

$3\frac{3}{4}$	4	4	4	4	5	5	5	5	6	6	6	6	7	7

$\square$ $\frac{2}{4}$	7	8	8	8	8	9	9	9	9	10				

LO: I can count in quarters up to 10 using a number line.

Challenge: Spot the equivalent fractions