Compare numbers within 50

1 Compare the numbers using **more** than or **less** than.

a

11	12	13	14	15	16	17	18	19	20

12 is _____ than 16. 16 is _____ than 12.

b

21	22	23	24	25	26	27	28	29	30

29 is _____ than 23. 23 is _____ than 29.

c

35	36	37	38	39	40	41	42	43	44

38 is _____ than 42. 42 is _____ than 38.

2 Use the number tracks to help you complete the comparisons.

a

11	12	13	14	15	16	17	18	19	20

☐ is more than ☐ ☐ is less than ☐

b

22	23	24	25	26	27	28	29	30	31

☐ is more than ☐ ☐ is less than ☐

c

35	36	37	38	39	40	41	42	43	44

☐ is less than ☐ ☐ is more than ☐

d

40	41	42	43	44	45	46	47	48	49

☐ is less than ☐ ☐ is more than ☐

© Primary Stars Education

Compare numbers within 50

1 Compare the numbers using more, less or equal. Use the number grid to help you.

1	2	3	4	5	6	7	8	9	10
11	12	13	14	15	16	17	18	19	20
21	22	23	24	25	26	27	28	29	30
31	32	33	34	35	36	37	38	39	40
41	42	43	44	45	46	47	48	49	50

a 11 is _____ than 14

b 17 is _____ than 22

c 19 is _____ than 12

d 20 is _____ than 16

e 24 is _____ than 21

f 25 is _____ to 25

g 27 is _____ than 26

h 29 is _____ than 32

i 31 is _____ than 35

j 36 is _____ to 36

k 38 is _____ than 33

l 39 is _____ than 29

m 36 is _____ than 42

n 41 is _____ than 44

o 45 is _____ to 45

p 50 is _____ to 50

q 50 is _____ than 25

r 49 is _____ than 29

s 46 is _____ than 36

t 37 is _____ than 38

© Primary Stars Education

Compare numbers within 50

1 Compare the numbers. Use the number tracks to help you.

a

22	23	24	25	26	27	28	29	30	31

[ ] is more than [ ] [ ] is less than [ ]

b

35	36	37	38	39	40	41	42	43	44

[ ] is less than [ ] [ ] is more than [ ]

c

40	41	42	43	44	45	46	47	48	49

[ ] is less than [ ] [ ] is more than [ ]

2 Use the number tracks to help you complete and create your own comparisons.

a

16	17	18	19	20	21	22	23	24	25

19 is _____ than 23. 23 is _____ than 19.

b

25	26	27	28	29	30	31	32	33	34

31 is _____ than 25. 25 is _____ than 31.

c

31	32	33	34	35	36	37	38	39	40

_____. _____.

d

39	40	41	42	43	44	45	46	47	48

_____. _____.

© Primary Stars Education

Compare numbers within 50

1 Compare the numbers using <, > and =. Use the number grid to help you.

1	2	3	4	5	6	7	8	9	10
11	12	13	14	15	16	17	18	19	20
21	22	23	24	25	26	27	28	29	30
31	32	33	34	35	36	37	38	39	40
41	42	43	44	45	46	47	48	49	50

a 11 ☐ 14

b 17 ☐ 13

c 24 ☐ 18

d 25 ☐ 25

e 29 ☐ 21

f twenty-four ☐ 27

g 26 ☐ thirty-one

h 33 ☐ 35

i thirty-six ☐ twenty-eight

j 37 ☐ thirty-two

k 39 ☐ 39

l 34 ☐ 41

m 47 ☐ 38

n forty-four ☐ forty-two

o forty-eight ☐ 46

p 45 ☐ 45

q 43 ☐ 49

r forty-seven ☐ fifty

s 2 tens 5 ones = ☐

t 3 tens 2 ones < ☐

© Primary Stars Education

Compare numbers within 50

1 Complete the table to make the comparisons true.

11	<	
25	>	
29		33
	<	37
	=	35
38		
40	<	
41	>	
43		49
50		47

2 Complete your own comparisons to make them true.

	>	
	=	
	<	
	>	
	<	

© Primary Stars Education

Compare numbers within 50

1 Compare the numbers using <, > and =. Use the number grid to help you.

1	2	3	4	5	6	7	8	9	10
11	12	13	14	15	16	17	18	19	20
21	22	23	24	25	26	27	28	29	30
31	32	33	34	35	36	37	38	39	40
41	42	43	44	45	46	47	48	49	50

a 12 ☐ 15

b 18 ☐ 17

c twenty-four ☐ 27

d 25 ☐ 23

e 29 ☐ 26

f 28 ☐ thirty-two

g thirty-five ☐ twenty-nine

h 34 ☐ thirty-one

i forty-three ☐ 39

j forty-seven ☐ fifty

k 39 ☐ 38 + 1

l 34 ☐ 41 - 1

m 1 ten 6 ones ☐ 1 ten 9 ones

n 2 tens 7 ones ☐ 2 tens 4 ones

o 3 tens 9 ones ☐ 4 tens 9 ones

p 24 + 1 ☐ 26 - 1

q 34 - 4 ☐ 29 + 2

r 3 tens 4 ones ☐ 4 tens 3 ones

s 40 + 2 ☐ 38 + 2

t 4 tens 6 ones ☐ 4 tens 2 ones

© Primary Stars Education

Answers

To avoid wasting paper & ink, please do not print this page.

© Primary Stars Education

Compare numbers within 50

1 Compare the numbers using **more** than or **less** than.

a

11	12	13	14	15	16	17	18	19	20

12 is less than 16. 16 is more than 12.

b

21	22	23	24	25	26	27	28	29	30

29 is more than 23. 23 is less than 29.

c

35	36	37	38	39	40	41	42	43	44

38 is less than 42. 42 is more than 38.

2 Use the number tracks to help you complete the comparisons.

a

11	12	13	14	15	16	17	18	19	20

18 is more than 14 14 is less than 18

b

22	23	24	25	26	27	28	29	30	31

31 is more than 25 25 is less than 31

c

35	36	37	38	39	40	41	42	43	44

37 is less than 43 43 is more than 37

d

40	41	42	43	44	45	46	47	48	49

41 is less than 47 47 is more than 41

© Primary Stars Education

Compare numbers within 50

1 Compare the numbers using more, less or equal. Use the number grid to help you.

1	2	3	4	5	6	7	8	9	10
11	12	13	14	15	16	17	18	19	20
21	22	23	24	25	26	27	28	29	30
31	32	33	34	35	36	37	38	39	40
41	42	43	44	45	46	47	48	49	50

a 11 is less than 14

b 17 is less than 22

c 19 is more than 12

d 20 is more than 16

e 24 is more than 21

f 25 is equal to 25

g 27 is more than 26

h 29 is less than 32

i 31 is less than 35

j 36 is equal to 36

k 38 is more than 33

l 39 is more than 29

m 36 is less than 42

n 41 is less than 44

o 45 is equal to 45

p 50 is equal to 50

q 50 is more than 25

r 49 is more than 29

s 46 is more than 36

t 37 is less than 38

© Primary Stars Education

Compare numbers within 50

1 Compare the numbers. Use the number tracks to help you.

a

22	23	24	25	26	27	28	29	30	31

30 is more than 26 26 is less than 30

b

35	36	37	38	39	40	41	42	43	44

39 is less than 42 42 is more than 39

c

40	41	42	43	44	45	46	47	48	49

43 is less than 49 49 is more than 43

2 Use the number tracks to help you complete the comparisons.

a

16	17	18	19	20	21	22	23	24	25

19 is less than 23. 23 is more than 19.

b

25	26	27	28	29	30	31	32	33	34

31 is more than 25. 25 is less than 31.

c

31	32	33	34	35	36	37	38	39	40

36 is less than 37. OR 37 is more than 36.

d

39	40	41	42	43	44	45	46	47	48

48 is more than 42. OR 42 is less than 48.

© Primary Stars Education

Compare numbers within 50

1 Compare the numbers using <, > and =. Use the number grid to help you.

1	2	3	4	5	6	7	8	9	10
11	12	13	14	15	16	17	18	19	20
21	22	23	24	25	26	27	28	29	30
31	32	33	34	35	36	37	38	39	40
41	42	43	44	45	46	47	48	49	50

a 11 [<] 14

b 17 [>] 13

c 24 [>] 18

d 25 [=] 25

e 29 [>] 21

f twenty-four [<] 27

g 26 [<] thirty-one

h 33 [<] 35

i thirty-six [>] twenty-eight

j 37 [>] thirty-two

k 39 [=] 39

l 34 [<] 41

m 47 [>] 38

n forty-four [>] forty-two

o forty-eight [>] 46

p 45 [=] 45

q 43 [<] 49

r forty-seven [<] fifty

s 2 tens 5 ones = [Any valid comparison]

t 3 tens 2 ones < [Any valid comparison]

© Primary Stars Education

Compare numbers within 50

1 Complete the table to make the comparisons true. Any valid comparison.

11	<	
25	>	
29		33
	<	37
	=	35
38		
40	<	
41	>	
43		49
50		47

2 Complete your own comparisons to make them true. Any valid comparison.

	>	
	=	
	<	
	>	
	<	

© Primary Stars Education

Compare numbers within 50

1 Compare the numbers using <, > and =. Use the number grid to help you.

1	2	3	4	5	6	7	8	9	10
11	12	13	14	15	16	17	18	19	20
21	22	23	24	25	26	27	28	29	30
31	32	33	34	35	36	37	38	39	40
41	42	43	44	45	46	47	48	49	50

a 12 [<] 15

b 18 [>] 17

c twenty-four [<] 27

d 25 [>] 23

e 29 [>] 26

f 28 [<] thirty-two

g thirty-five [>] twenty-nine

h 34 [>] thirty-one

i forty-three [>] 39

j forty-seven [<] fifty

k 39 [=] 38 + 1

l 34 [<] 41 - 1

m 1 ten 6 ones [<] 1 ten 9 ones

n 2 tens 7 ones [>] 2 tens 4 ones

o 3 tens 9 ones [<] 4 tens 9 ones

p 24 + 1 [=] 26 - 1

q 34 - 4 [<] 29 + 2

r 3 tens 4 ones [<] 4 tens 3 ones

s 40 + 2 [>] 38 + 2

t 4 tens 6 ones [>] 4 tens 2 ones

© Primary Stars Education