Quarter To

Read the times and show them on the clock faces by drawing the minute hand and hour hand.

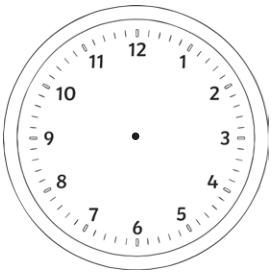

quarter to 12

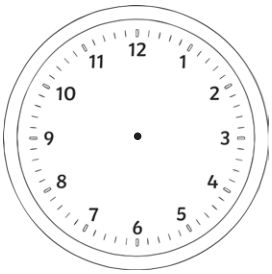

quarter to 1

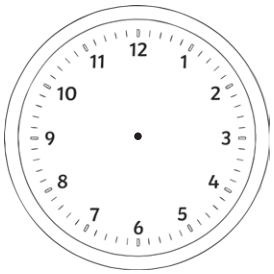

quarter to 10

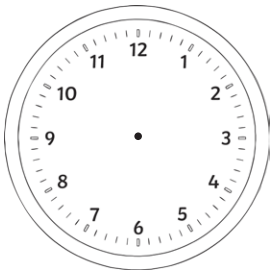

quarter to 3

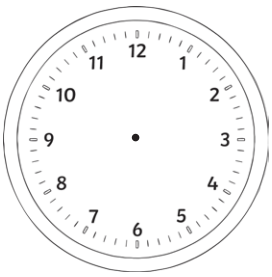

quarter to 8

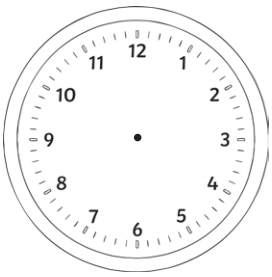

quarter to 7

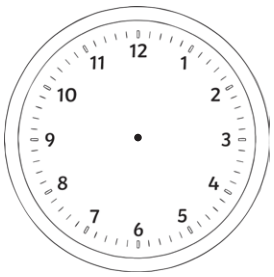

quarter to 9

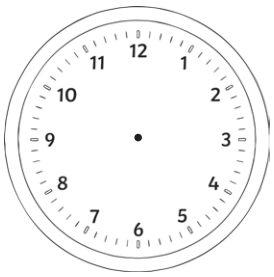

quarter to 2

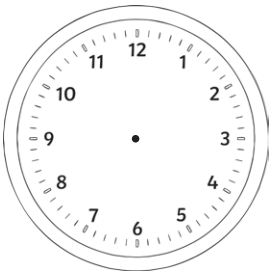

quarter to 4

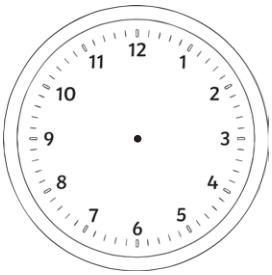

quarter to 5

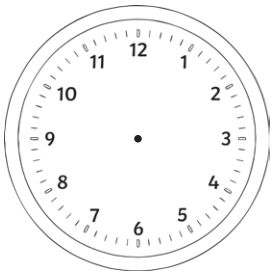

quarter to 6

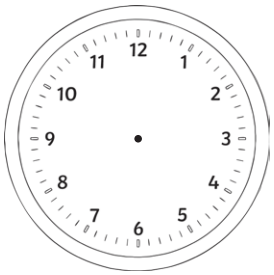

quarter to 11

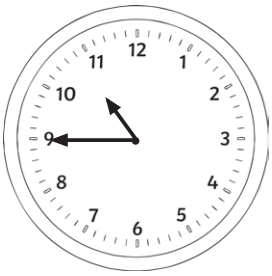

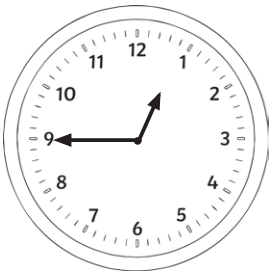

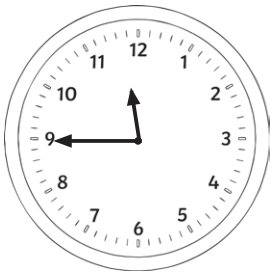

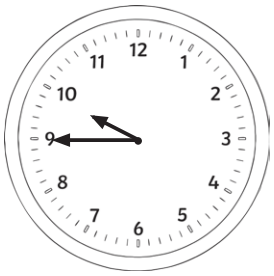

visit twinkl.com

Quarter To - Answers

Read the times and show them on the clock faces by drawing the minute hand and hour hand.

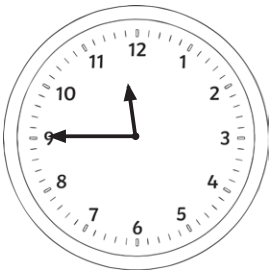

quarter to 12

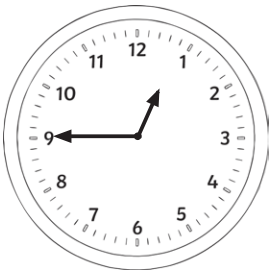

quarter to 1

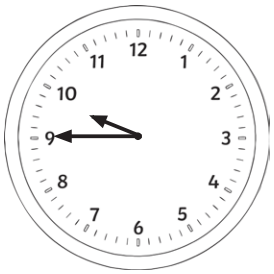

quarter to 10

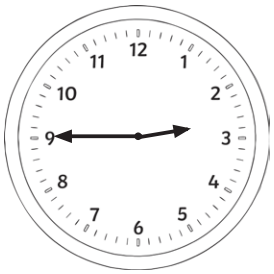

quarter to 3

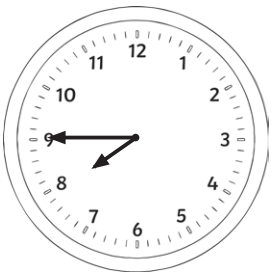

quarter to 8

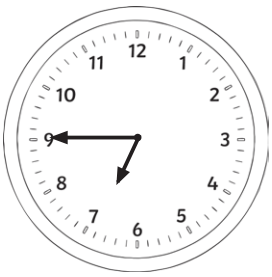

quarter to 7

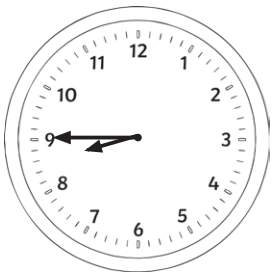

quarter to 9

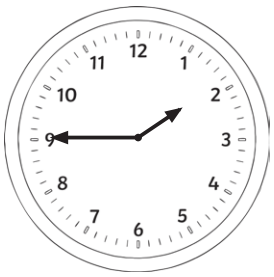

quarter to 2

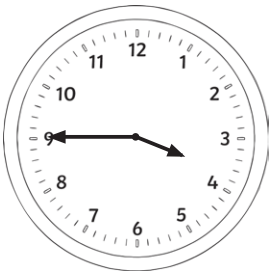

quarter to 4

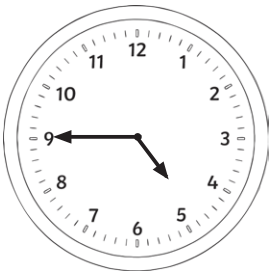

quarter to 5

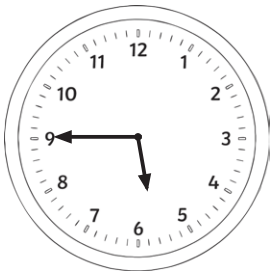

quarter to 6

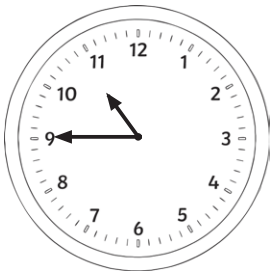

quarter to 11

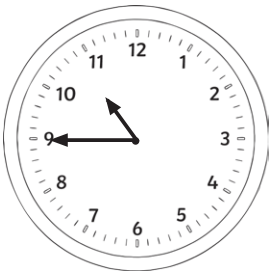

quarter to 11

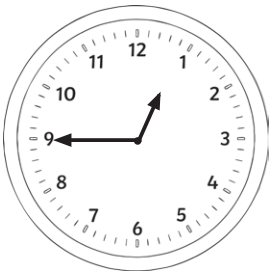

quarter to 1

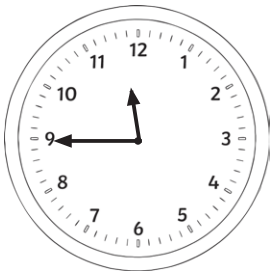

quarter to 12

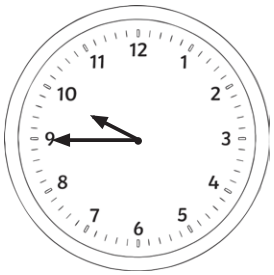

quarter to 10

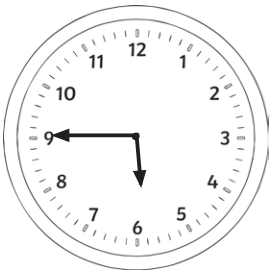

quarter to 6

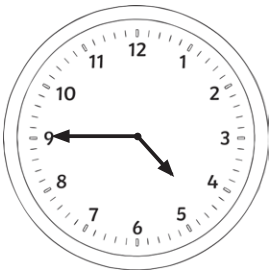

quarter to 5

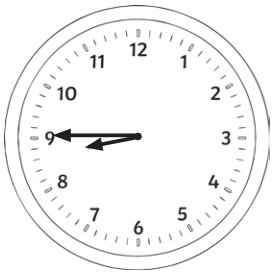

quarter to 9

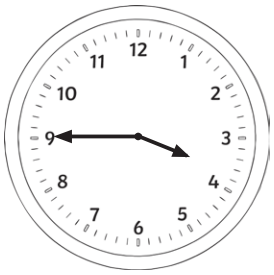

quarter to 4

visit twinkl.com