Varied Fluency
Step 1: O'clock and Half Past

National Curriculum Objectives:

Mathematics Year 2: (2M4a) Tell and write the time to five minutes, including quarter past/to the hour and draw the hands on a clock face to show these times
Mathematics Year 2: (2M4b) Compare and sequence intervals of time

Differentiation:

Developing Questions to support telling the time to o'clock and half past. Including drawing on minute hands, recognising clocks on the hour or at half past the hour.
Expected Questions to support telling the time to o'clock and half past. Including drawing on minute and hour hands, recognising clocks on the hour or at half past the hour.
Greater Depth Questions to support telling the time to o'clock and half past. Including drawing on minute and hour hands, recognising clocks on the hour or at half past the hour and telling the time when not all numerical hours are shown.

More Year 2 Time resources.

Did you like this resource? Don't forget to review it on our website.

© Classroom Secrets Limited 2018

O'clock and Half Past

1a.

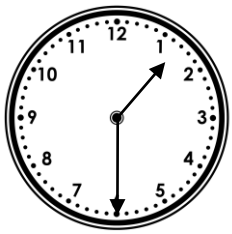

Write the time shown on this clock.
It is _____ past ____.

D

VF

2a.

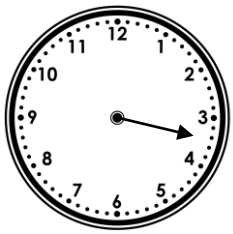

Draw the missing hand on the clock so that it shows the correct time written beneath it.

Half past 3

D

VF

3a.

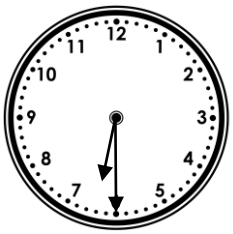

Draw a line to match the clock to the correct written time.

Half past 6

6 o'clock

Half past 5

D

VF

4a. Match the events to the time they are most likely to happen.

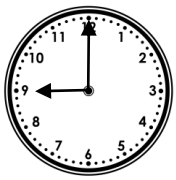

School starts

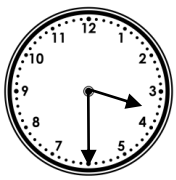

Going home

D

VF

O'clock and Half Past

1b.

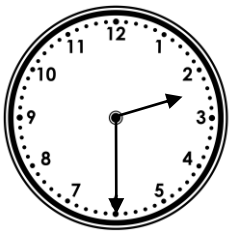

Write the time shown on this clock.
It is _____ past ____.

D

VF

2b.

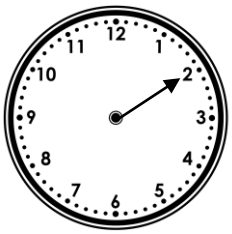

Draw the missing hand on the clock so that it shows the correct time written beneath it.

2 o'clock

D

VF

3b.

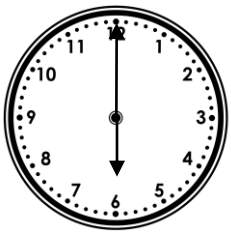

Match the clock to the correct written time.

Half past 6

6 o'clock

Half past 5

D

VF

4b. Match the events to the time they are most likely to happen.

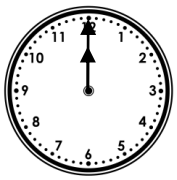

Walk to school

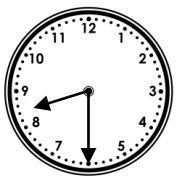

Lunch

D

VF

© Classroom Secrets Limited 2018

O'clock and Half Past

5a.

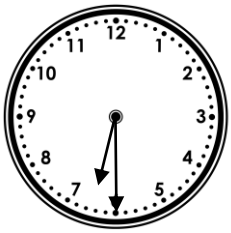

Write the time shown on this clock.

VF

6a.

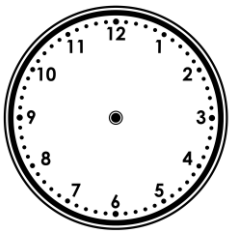

Draw the missing hands on the clock so that it shows the correct time written beneath it.

Half past 1

VF

7a.

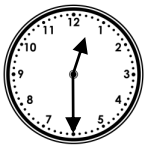

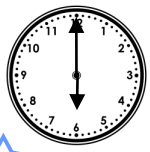

Draw a line to match the clocks to the correct written time.

- Half past 6
- 6 o'clock
- Half past 12

VF

8a.

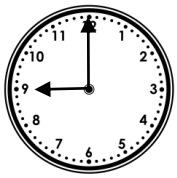

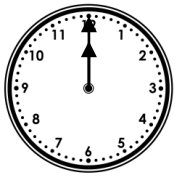

Match the times to the things you might do at that time.

- Eat lunch
- Eat breakfast
- Start school

VF

O'clock and Half Past

5b.

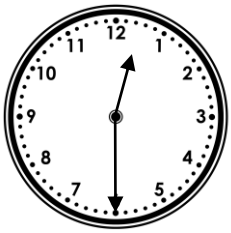

Write the time shown on this clock.

VF

6b.

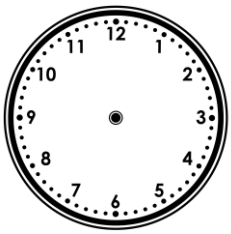

Draw the missing hands on the clock so that it shows the correct time written beneath it.

6 o'clock

VF

7b.

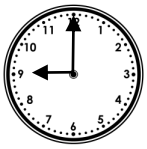

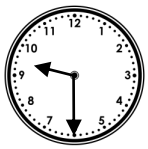

Draw a line to match the clocks to the correct written time.

- Half past 9
- 9 o'clock
- 9 past 6

VF

8b.

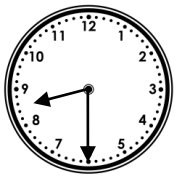

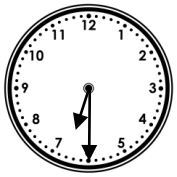

Match the times to the things you might do at that time.

- Have dinner
- Eat lunch
- Go to school

VF

© Classroom Secrets Limited 2018

O’clock and Half Past

9a.

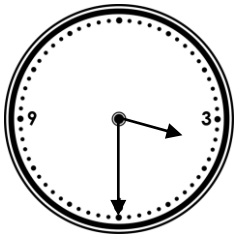

Write the time shown on this clock.

GD VF

10a.

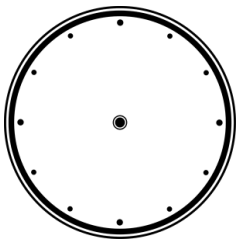

Draw the missing hands on the clock so that it shows the correct time written beneath it.

Half past 12

GD VF

11a.

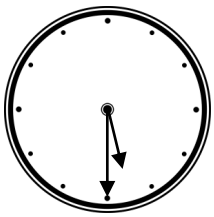

Draw a line to match the clock to the correct written time.

- Half past 6
- 6 o’clock
- Half past 5

GD VF

12a.

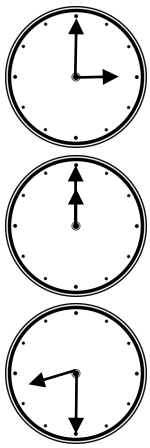

Match the words to the clocks.

- Going to school
- Having lunch
- 3 o’clock

GD VF

O’clock and Half Past

9b.

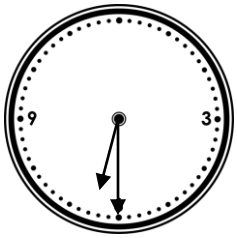

Write the time shown on this clock.

GD VF

10b.

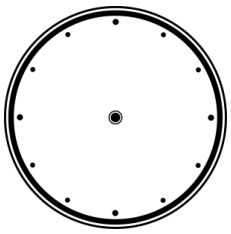

Draw the missing hands on the clock so that it shows the correct time written beneath it.

3 o’clock

GD VF

11b.

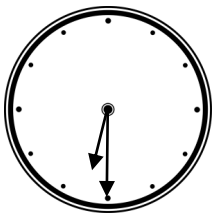

Draw a line to match the clock to the correct written time.

- Half past 6
- 6 o’clock
- Half past 5

GD VF

12b.

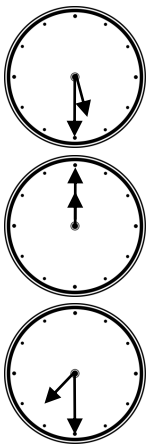

Match the words to the clocks.

- Breakfast
- Lunch
- Half past 5

GD VF

© Classroom Secrets Limited 2018

Varied Fluency
O'clock and Half Past

Developing

1a. Half Past 1

2a.

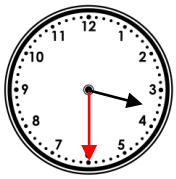

3a.

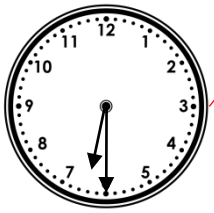

- Half past 6
- 6 O'clock
- Half past 5

4a.

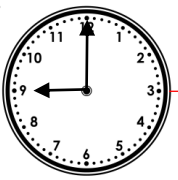

- School starts

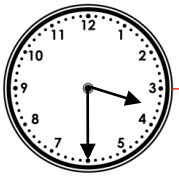

- Going home

Expected

5a. Half Past 6

6a.

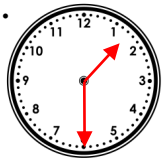

7a.

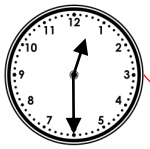

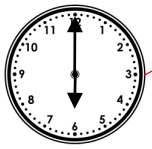

- Half past 6
- 6 O'clock
- Half past 12

Varied Fluency
O'clock and Half Past

Developing

1b. Half Past 2

2b.

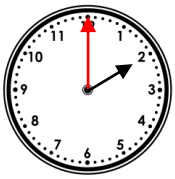

3b.

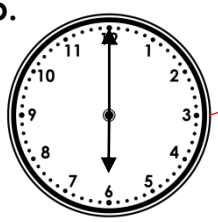

- Half past 6
- 6 O'clock
- Half past 5

4b.

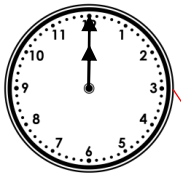

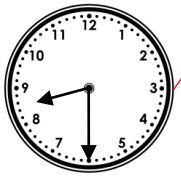

- Walk to school
- Lunch

Expected

5b. Half Past 12

6b.

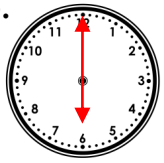

7b.

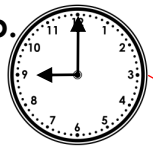

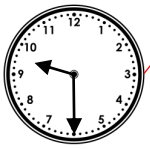

- Half past 9
- 9 o'clock
- 9 past 6

© Classroom Secrets Limited 2018

Varied Fluency
O'clock and Half Past

8a.

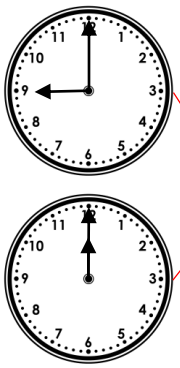

Eat lunch

Eat breakfast

Start school

Varied Fluency
O'clock and Half Past

8b.

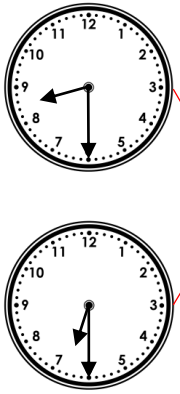

Have dinner

Eat lunch

Go to school

Greater Depth

9a. Half past 3

10a.

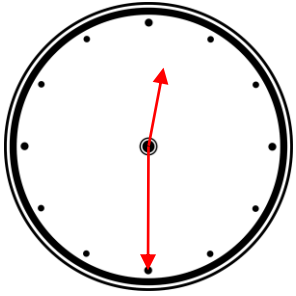

Greater Depth

9b. Half past 6

10b.

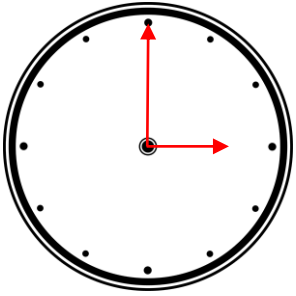

11a.

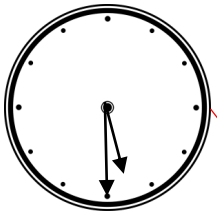

Half past 6

6 O'clock

Half past 5

11b.

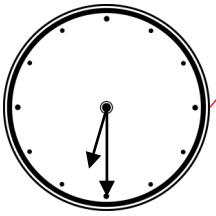

Half past 6

6 O'clock

Half past 5

12a.

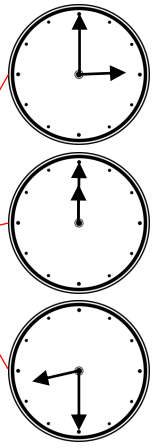

Going to school

Having lunch

3 o'clock

12b.

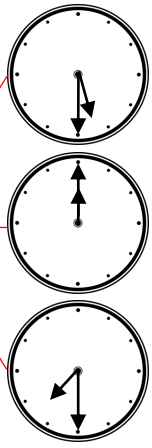

Breakfast

Lunch

Half past 5

© Classroom Secrets Limited 2018