Medium

Draw the hands on the clocks to show the times. Think about the length of each hand.

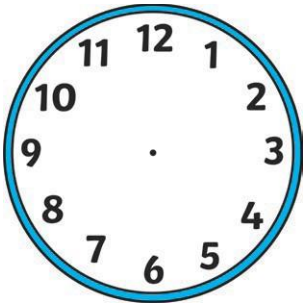
6 o'clock

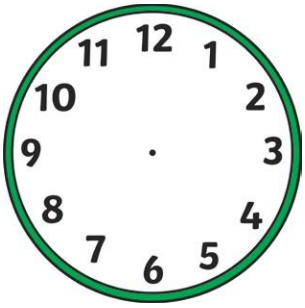
11 o'clock

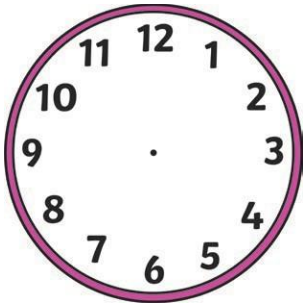
8 o'clock

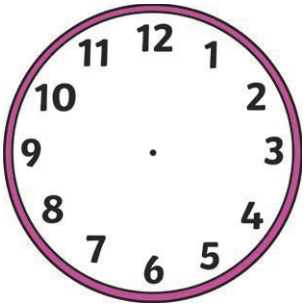
half past 5

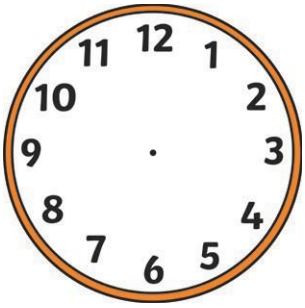
half past 9

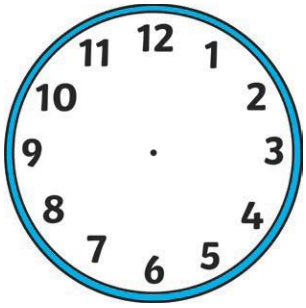
half past 10

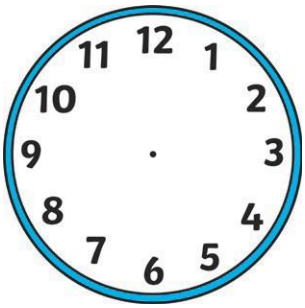
half past 4

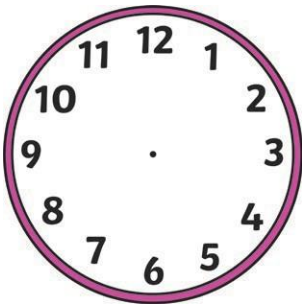
half past 6

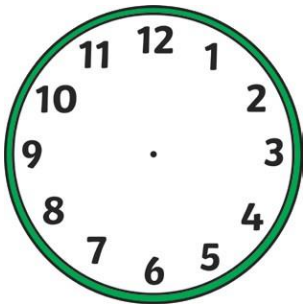
half past 8

Challenge: Can you show quarter past times?

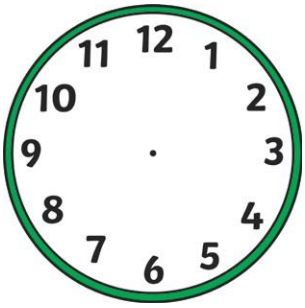
quarter past 2

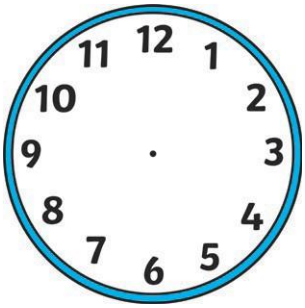
quarter past 5

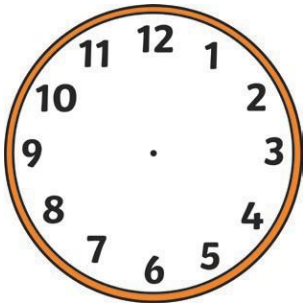
quarter past 7