Make and Count

Make the amount shown with multilink cubes. Count them. Then complete the sentences below. The first one has been completed for you.

Make	Count	Complete
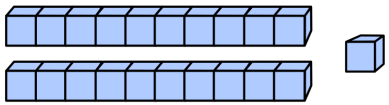	21	There are 2 tens. There is 1 one.
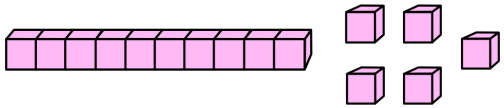		There is 1 ten. There are ____ ones.
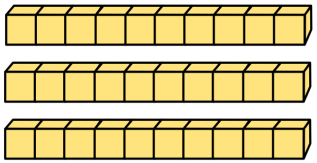		There are ____ tens. There are ____ ones.
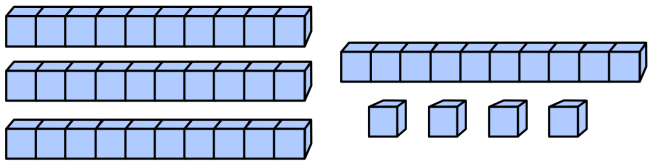		There are ____ tens. There are ____ ones.
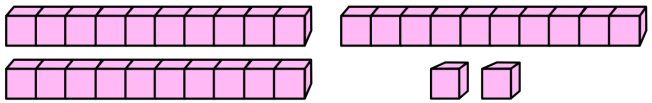		There are ____ tens. There are ____ ones.

© Primary Stars Education

Make and Count

Make the amount shown with multilink cubes. Count them. Then complete the sentences below.

Make	Count	Complete
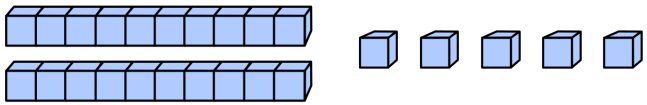		There are ____ tens. There is 5 ones.
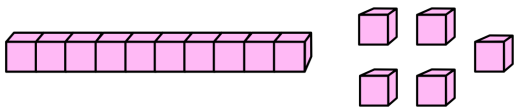		There is ____ ten. There are ____ ones.
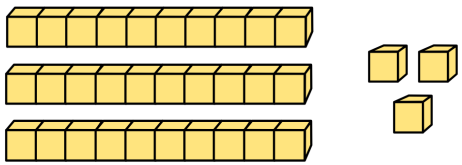		There are ____ tens. There are ____ ones.
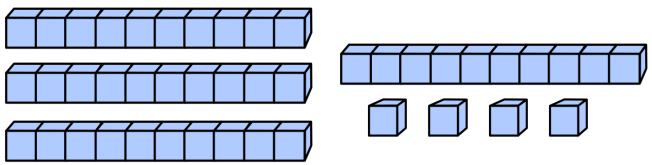		There are ____ tens. There are ____ ones.
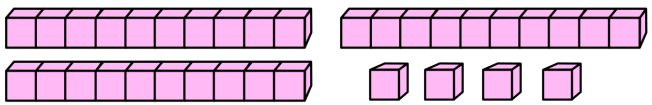		There are ____ tens. There are ____ ones.

© Primary Stars Education

Make and Count

Make the amount shown with multilink cubes. Count them. Then create sentences partitioning the number into tens and ones.

Make	Count	Complete
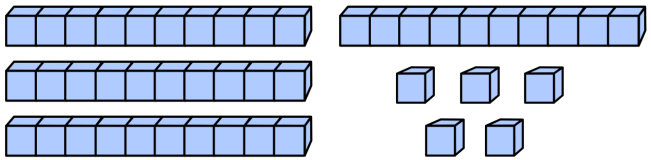		There are ____ tens. There are ____ ones.
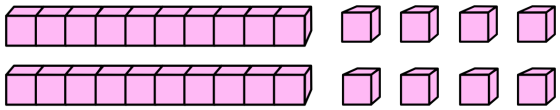		
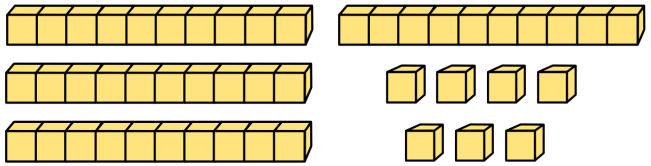		
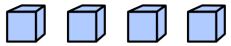		
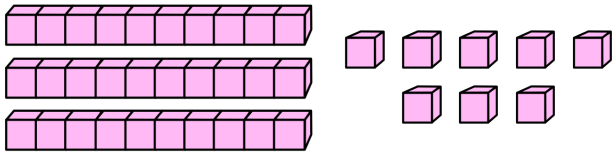		

© Primary Stars Education

Answers - Make and Count

Make the amount shown with multilink cubes. Count them. Then complete the sentences below. The first one has been completed for you.

Make	Count	Complete
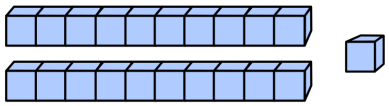	21	There are 2 tens. There is 1 one.
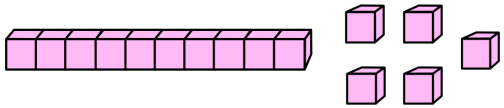	15	There is 1 ten. There are __5__ ones.
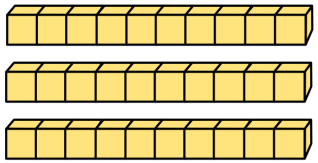	30	There are __3__ tens. There are __0__ ones.
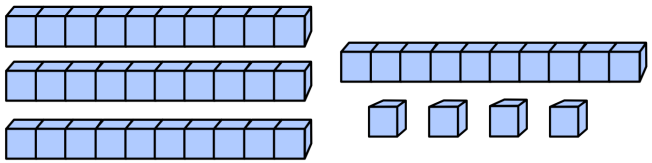	44	There are __4__ tens. There are __4__ ones.
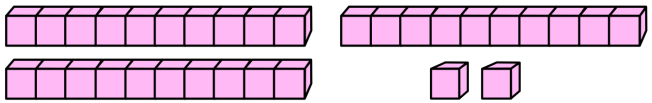	32	There are __3__ tens. There are __2__ ones.

© Primary Stars Education

Answers - Make and Count

Make the amount shown with multilink cubes. Count them. Then complete the sentences below.

Make	Count	Complete
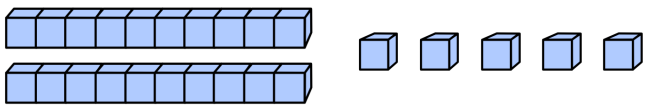	25	There are __2__ tens. There is 5 ones.
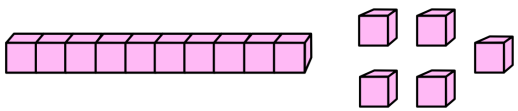	15	There is __1__ ten. There are __5__ ones.
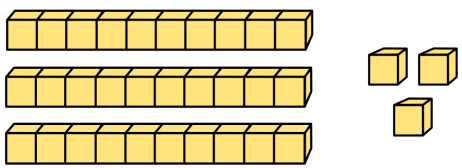	33	There are __3__ tens. There are __3__ ones.
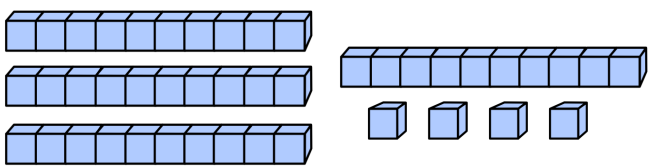	44	There are __4__ tens. There are __4__ ones.
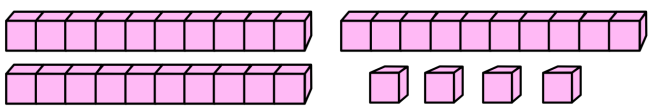	34	There are __3__ tens. There are __4__ ones.

© Primary Stars Education

Answers - Make and Count

Make the amount shown with multilink cubes. Count them. Then create sentences partitioning the number into tens and ones.

Make	Count	Complete
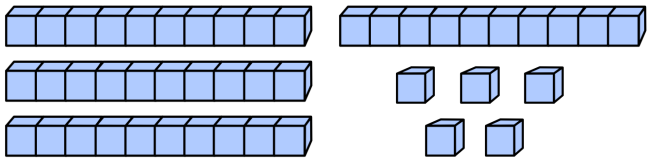	45	There are 4 tens. There are 5 ones.
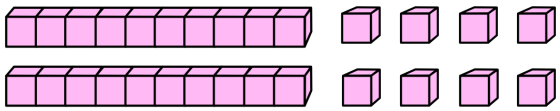	28	There are 2 tens. There are 8 ones.
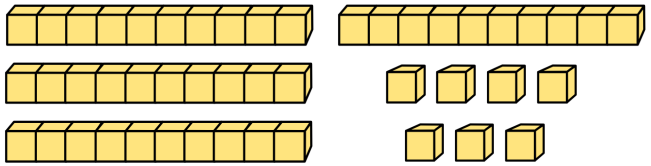	47	There are 4 tens. There are 7 ones.
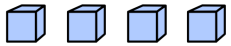	4	There are 0 tens. There are 4 ones.
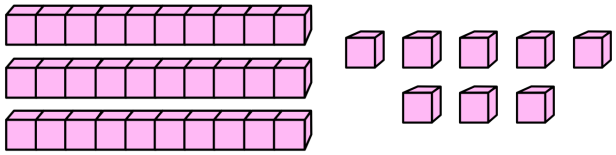	38	There are 3 tens. There are 8 ones.

© Primary Stars Education