Year 1 Spring 2 Maths Activity Mat 5

Section 1

Put a ring around the odd numbers.

5, 11, 10, 4, 9, 2

Section 2

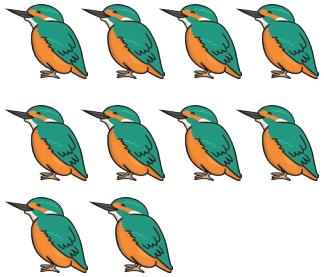

Group the birds into 2s. How many groups do you have?

Section 3

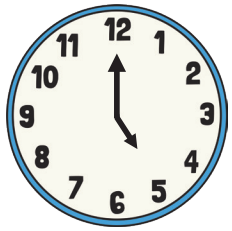

What time is shown?

Section 4

Make the highest number you can with the cards. You can only use each card once.

4 7 1

Section 5

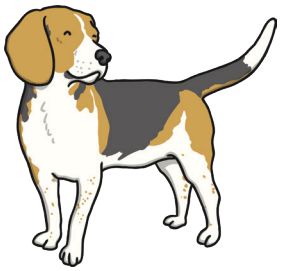

How many legs would two dogs have altogether?

Section 6

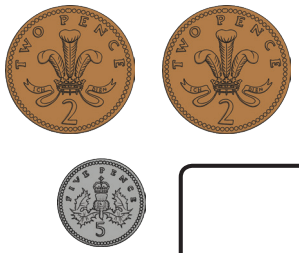

Add the coins together.

Section 7

If 14 = 10 + 4,

then 17 =

Section 8

80 - 30 =

Year 1 Spring 2 Maths Activity Mat 5 Answers

Section 1

Put a ring around the odd numbers.

5, 11, 10, 4, 9, 2

Section 2

Group the birds into 2s. How many groups do you have?

5

Section 3

What time is shown?

5 o'clock

Section 4

Make the highest number you can with the cards. You can only use each card once.

4 **7** **1**

741

Section 5

How many legs would two dogs have altogether?

8

Section 6

Add the coins together.

9p

Section 7

If 14 = 10 + 4,

then 17 =

10 + 7

Section 8

80 - 30 = **50**

Year 1 Spring 2 Maths Activity Mat 5

Section 1

Put a ring around the odd numbers.

14, 17, 21, 16,

19, 20

Section 2

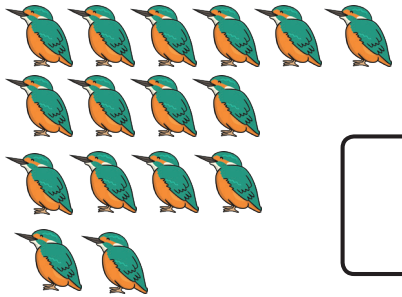

Group the birds into 2s. How many groups do you have?

Section 3

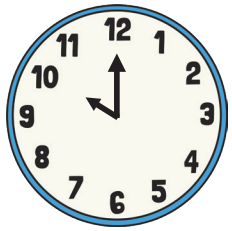

What time is shown?

Section 4

Make the highest number you can with the cards. You can only use each card once.

3 8 2

Section 5

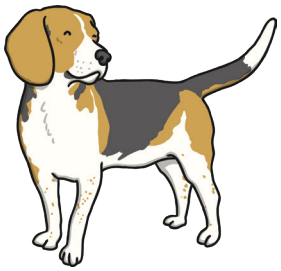

How many legs would three dogs have altogether?

Section 6

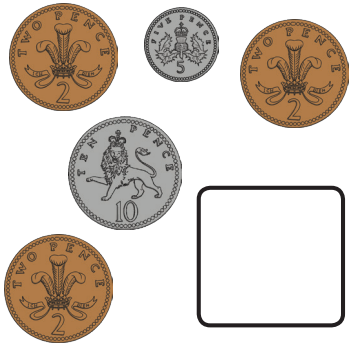

Add the coins together.

Section 7

If 23 = 20 + 3,

then 28 =

Section 8

120 – 50 =

Year 1 Spring 2 Maths Activity Mat 5 Answers

Section 1

Put a ring around the odd numbers.

14, 17, 21, 16, 19, 20

Section 2

Group the birds into 2s. How many groups do you have?

8

Section 3

What time is shown?

10 o'clock

Section 4

Make the highest number you can with the cards. You can only use each card once.

3 **8** **2**

832

Section 5

How many legs would three dogs have altogether?

12

Section 6

Add the coins together.

21p

Section 7

If 23 = 20 + 3, then 28 =

20 + 8

Section 8

120 – 50 = **70**

Year 1 Spring 2 Maths Activity Mat 5

Section 1

Put a ring around the odd numbers.

18, 27, 21, 45,

30, 33

Section 2

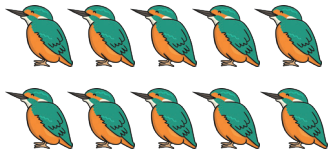

Group the birds into 5s. How many groups do you have?

Section 3

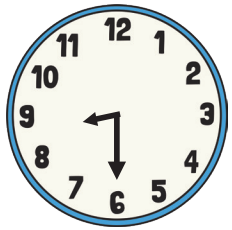

What time is shown?

Section 4

Make the highest number you can with the cards. You can only use each card once.

2 9 3 6

Section 5

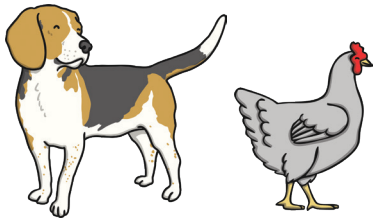

How many legs would four dogs and five chickens have altogether?

Section 6

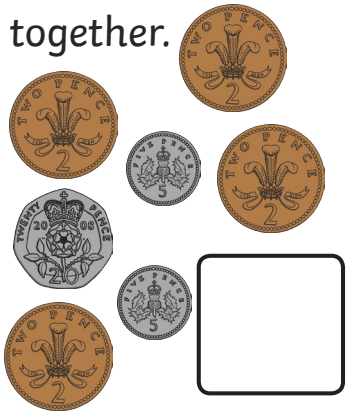

Add the coins together.

Section 7

If 35 = 30 + 5,

then 58 =

Section 8

210 – 120 =

Year 1 Spring 2 Maths Activity Mat 5 Answers

Section 1

Put a ring around the odd numbers.

18, 27, 21, 45, 30, 33

Section 2

Group the birds into 5s. How many groups do you have?

2

Section 3

What time is shown?

half past eight

Section 4

Make the highest number you can with the cards. You can only use each card once.

2 **9** **3** **6**

9632

Section 5

How many legs would four dogs and five chickens have altogether?

26

Section 6

Add the coins together.

38p

Section 7

If 35 = 30 + 5, then 58 =

50 + 8

Section 8

210 – 120 = **90**