Year 1 Spring 2 Maths Activity Mat 3

Section 1

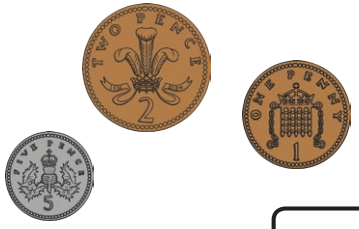

Add the coins together.

Section 2

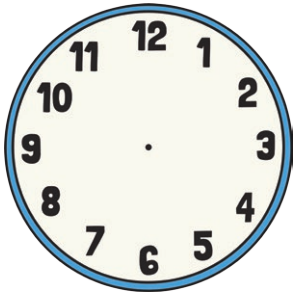

Draw 8 o'clock on the clock face.

Section 3

Fill in the missing numbers.

4, 5, ☐, 7, ☐, ☐

Section 4

Use two cards to make a number greater than 40.

2	6	3	1

☐

Section 5

12 is six more than...

☐

Section 6

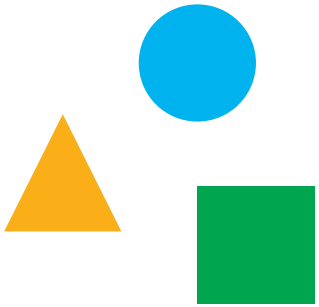

Put a ring around the triangle.

Section 7

6 + ☐ = 11

Section 8

Circle the shortest time.

one minute **one second**

one year **one week**

Year 1 Spring 2 Maths Activity Mat 3 Answers

Section 1

Add the coins together.

8p

Section 2

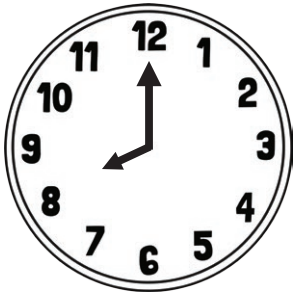

Draw 8 o'clock on the clock face.

Section 3

Fill in the missing numbers.

4, 5, **6**, 7, **8**, **9**

Section 4

Use two cards to make a number greater than 40.

2 **6** **3** **1**

61 or 62 or 63

Section 5

12 is six more than...

6

Section 6

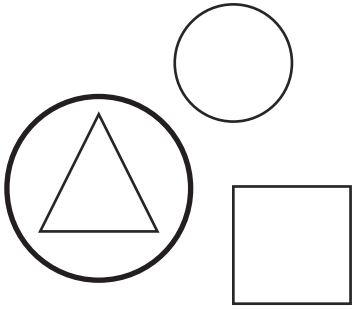

Put a ring around the triangle.

Section 7

6 + **5** = 11

Section 8

Circle the shortest time.

one minute **one second**

one year **one week**

Year 1 Spring 2 Maths Activity Mat 3

Section 1

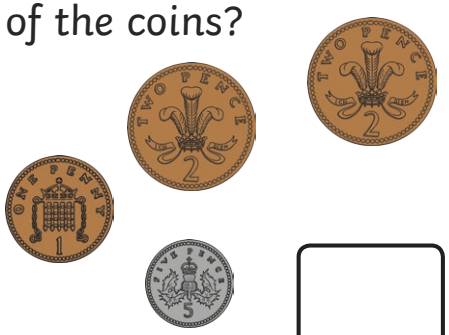

What is half the value of the coins?

Section 2

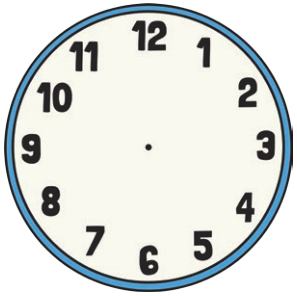

Draw 11 o'clock on the clock face.

Section 3

Fill in the missing numbers.

4, ☐, 8, 10, ☐, ☐

Section 4

Use two cards to make a number less than 20.

4 7 1 9

☐

Section 5

20 is 12 more than...

☐

Section 6

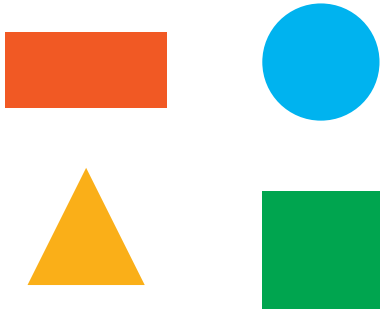

Put a ring around the four-sided shapes.

Section 7

12 + ☐ = 19

Section 8

Circle the longest time.

one minute **30 seconds**

one hour **one day**

Year 1 Spring 2 Maths Activity Mat 3 Answers

Section 1

What is half the value of the coins?

5p

Section 2

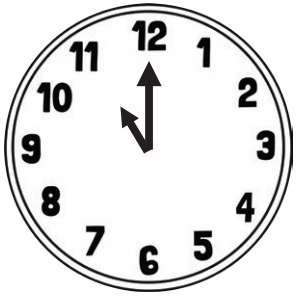

Draw 11 o'clock on the clock face.

Section 3

Fill in the missing numbers.

4, 6, 8, 10, 12, 14

Section 4

Use two cards to make a number less than 20.

4 **7** **1** **9**

14 or 17 or 19

Section 5

20 is 12 more than...

8

Section 6

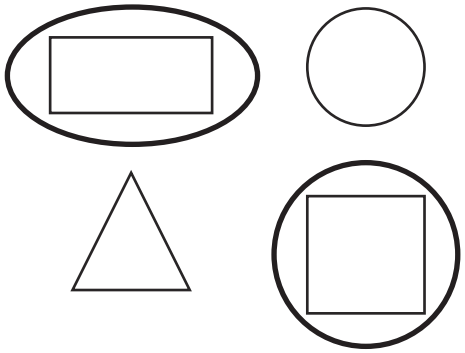

Put a ring around the four-sided shapes.

Section 7

12 + **7** = 19

Section 8

Circle the longest time.

one minute **30 seconds**

one hour **one day**

Year 1 Spring 2 Maths Activity Mat 3

Section 1

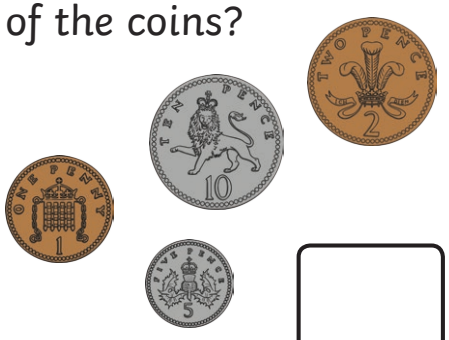

What is half the value of the coins?

Section 2

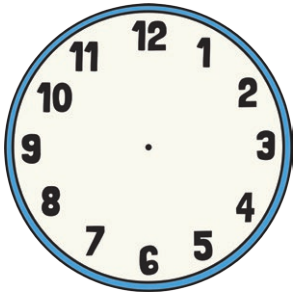

Draw half past seven on the clock face.

Section 3

Fill in the missing numbers.

45, 40, ☐, ☐, 25, ☐

Section 4

Use two cards to make the number closest to 70.

5 6 7 2 3

☐

Section 5

31 is 17 more than...

☐

Section 6

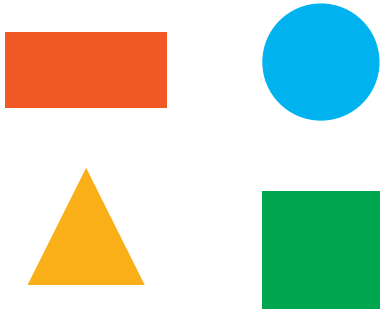

Put a ring around the quadrilaterals.

Section 7

26 - ☐ = 12

Section 8

Circle the shortest time.

100 minutes **75 seconds**

four days **one week**

Year 1 Spring 2 Maths Activity Mat 3 Answers

Section 1

What is half the value of the coins?

9p

Section 2

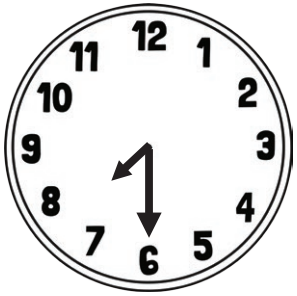

Draw half past seven on the clock face.

Section 3

Fill in the missing numbers.

45, 40, **35**, **30**, 25, **20**

Section 4

Use two cards to make the number closest to 70.

5 **6** **7** **2** **3**

72

Section 5

31 is 17 more than...

14

Section 6

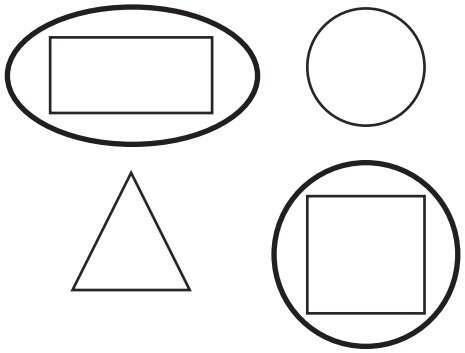

Put a ring around the quadrilaterals.

Section 7

26 - **14** = 12

Section 8

Circle the shortest time.

100 minutes **75 seconds**

four days **one week**