Year 1 Spring 1 Maths Activity Mat 2

Section 1

Which number is 3 more than 6? Tick the answer.

7 **10** **9**

Section 2

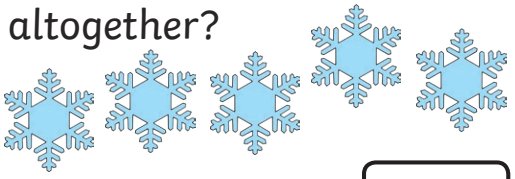

Draw 3 more snowflakes.

How many do you have altogether?

Section 3

8 + 2 =

6 - 3 =

4 + 5 =

Section 4

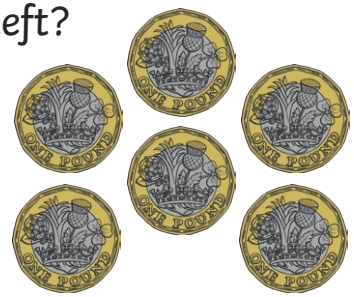

Will spends 4 £1 coins.

How much does he have left?

Section 5

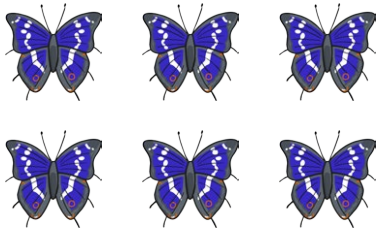

Group the butterflies in twos.

How many groups are there?

Section 6

Circle the even numbers.

12 6

9

4 7

Section 7

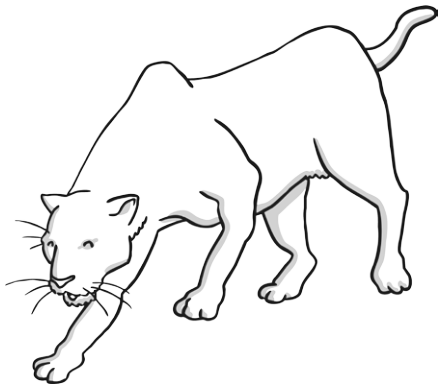

Draw 7 spots onto the leopard.

Section 8

What is the missing number?

11, 12, 13, 14, ?, 16, 17.

Year 1 Spring 1 Maths Activity Mat 2 Answers

Section 1

Which number is 3 more than 6? Tick the answer.

7 **10** **9**

☐ ☐ ☑

Section 2

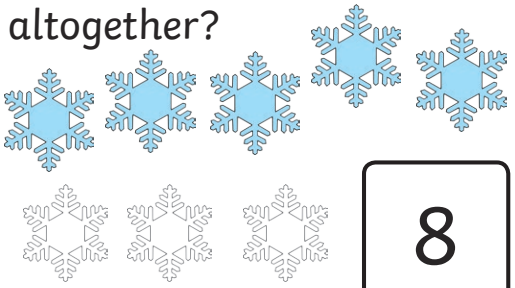

Draw 3 more snowflakes.

How many do you have altogether?

8

Section 3

8 + 2 = 10

6 - 3 = 3

4 + 5 = 9

Section 4

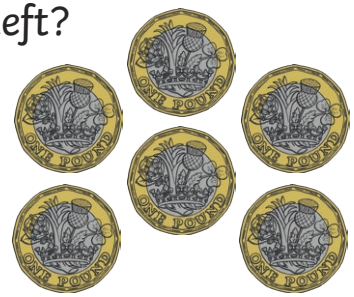

Will spends 4 £1 coins.

How much does he have left?

£2

Section 5

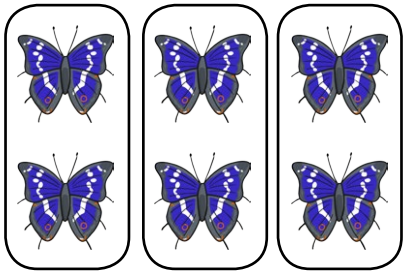

Group the butterflies in twos.

How many groups are there?

3

Section 6

Circle the even numbers.

(12) (6)

9

(4) 7

Section 7

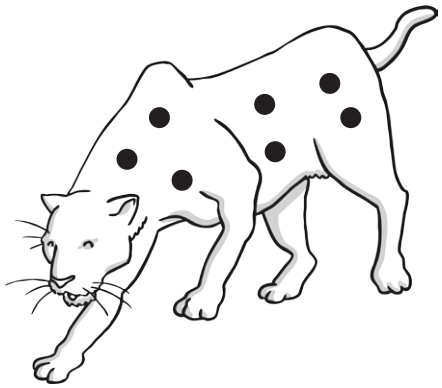

Draw 7 spots onto the leopard.

Section 8

What is the missing number?

11, 12, 13, 14, ?, 16, 17.

15

Year 1 Spring 1 Maths Activity Mat 2

Section 1

Which number is 5 more than 7? Tick the answer.

12 **14** **10**

Section 2

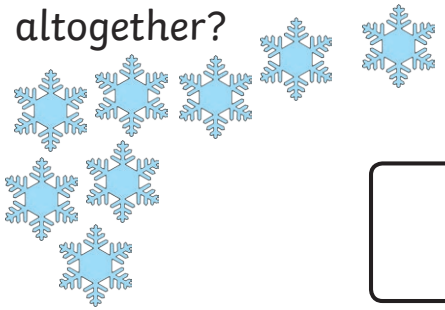

Draw 4 more snowflakes.

How many do you have altogether?

Section 3

7 + 4 =

9 - 6 =

4 + 8 =

Section 4

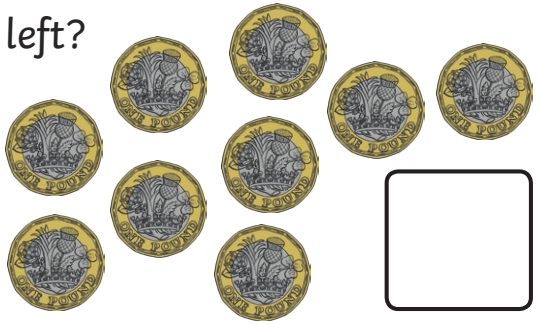

Aliyan spends 6 £1 coins.

How much does he have left?

Section 5

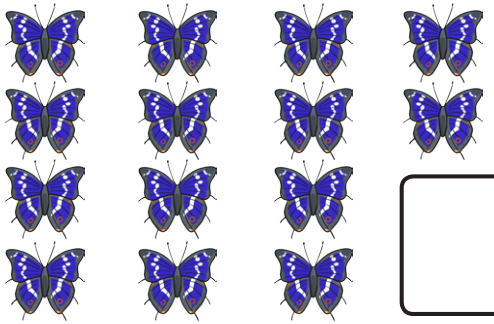

Group the butterflies in twos.

How many groups are there?

Section 6

Circle the even numbers.

14 5

11

18 8

Section 7

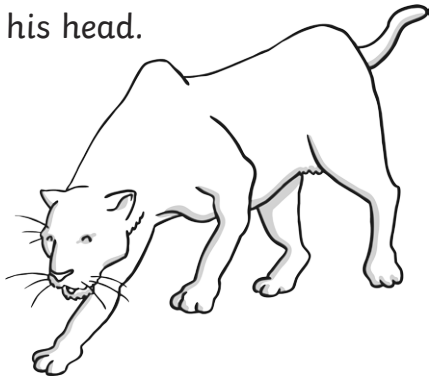

Draw 11 spots onto the leopard, putting at least 2 on his head.

Section 8

What is the missing number?

20, 30, 40, ?, 60, 70.

Year 1 Spring 1 Maths Activity Mat 2 Answers

Section 1

Which number is 5 more than 7? Tick the answer.

12	14	10
✓		

Section 2

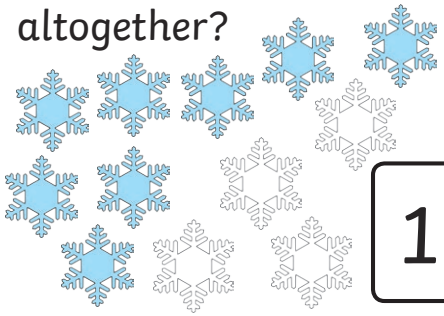

Draw 4 more snowflakes.

How many do you have altogether?

12

Section 3

7 + 4 = 11

9 - 6 = 3

4 + 8 = 12

Section 4

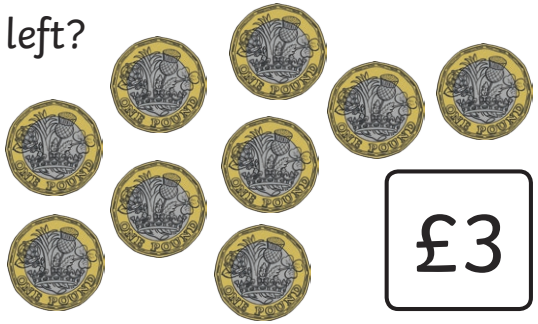

Aliyan spends 6 £1 coins.

How much does he have left?

£3

Section 5

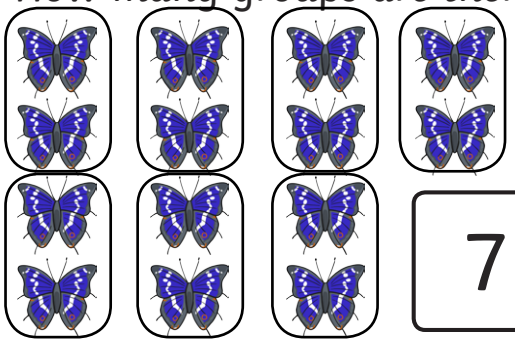

Group the butterflies in twos.

How many groups are there?

7

Section 6

Circle the even numbers.

14 5 11 18 8

Section 7

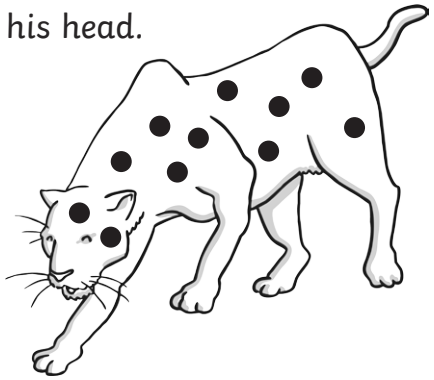

Draw 11 spots onto the leopard, putting at least 2 on his head.

Section 8

What is the missing number?

20, 30, 40, ?, 60, 70.

50

Year 1 Spring 1 Maths Activity Mat 2

Section 1

14 is 5 more than which number? Tick the answer.

8 **11** **9**

Section 2

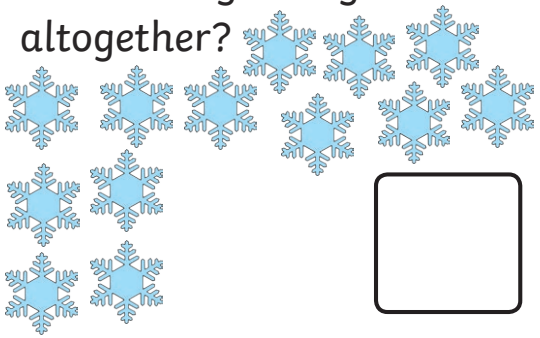

Draw 6 more snowflakes.

How many do you have altogether?

Section 3

13 - 8 =

14 + 9 =

15 - 6 =

Section 4

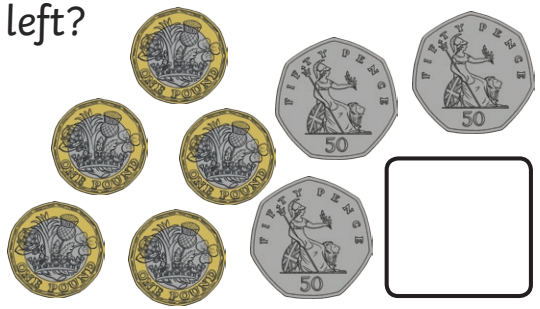

Millie spends £3.50.

How much does she have left?

Section 5

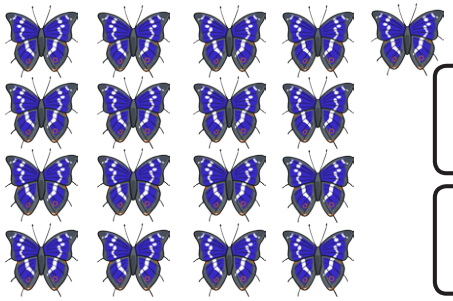

Group the butterflies in twos.
How many groups are there?
How many were left over?

Section 6

Circle the odd numbers.

23 10

18

14 11

Section 7

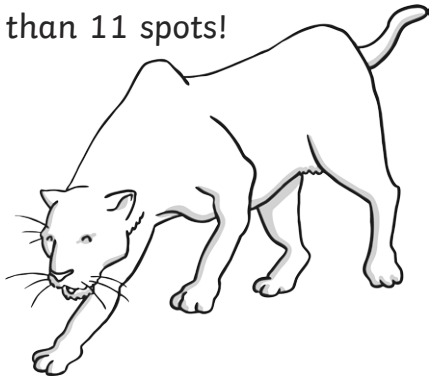

Draw an even number of spots on the leopard. Draw no more than 11 spots!

Section 8

What is the missing number?

15, 20, 25, ?, 35, 40, 45.

Year 1 Spring 1 Maths Activity Mat 2 Answers

Section 1

14 is 5 more than which number? Tick the answer.

8	11	9
☐	☐	☑

Section 2

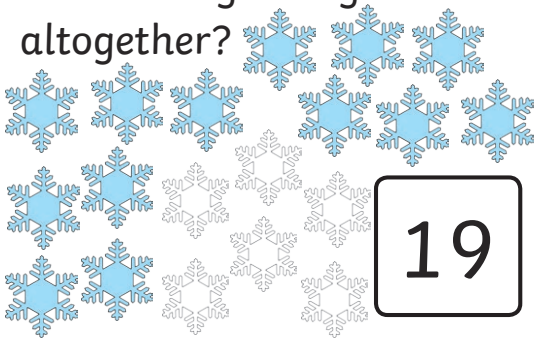

Draw 6 more snowflakes.

How many do you have altogether?

19

Section 3

13 - 8 = 5

14 + 9 = 23

15 - 6 = 9

Section 4

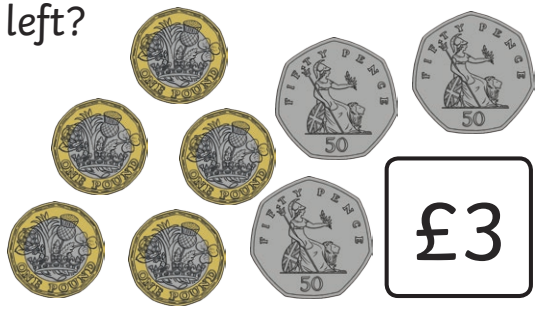

Millie spends £3.50.

How much does she have left?

£3

Section 5

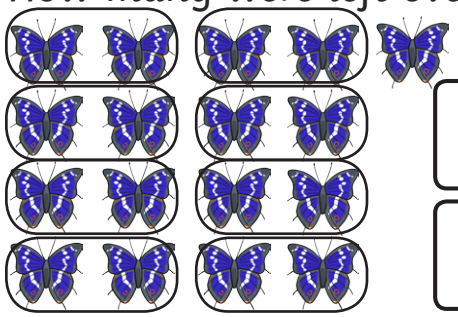

Group the butterflies in twos.

How many groups are there?

How many were left over?

8

1

Section 6

Circle the odd numbers.

23 10

18

14 11

Section 7

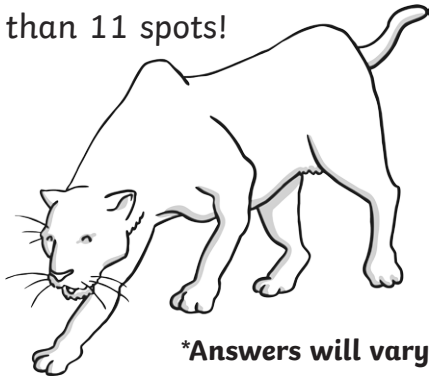

Draw an even number of spots on the leopard. Draw no more than 11 spots!

*Answers will vary

Section 8

What is the missing number?

15, 20, 25, ?, 35, 40, 45.

30