Tell the Time: Writing the Time

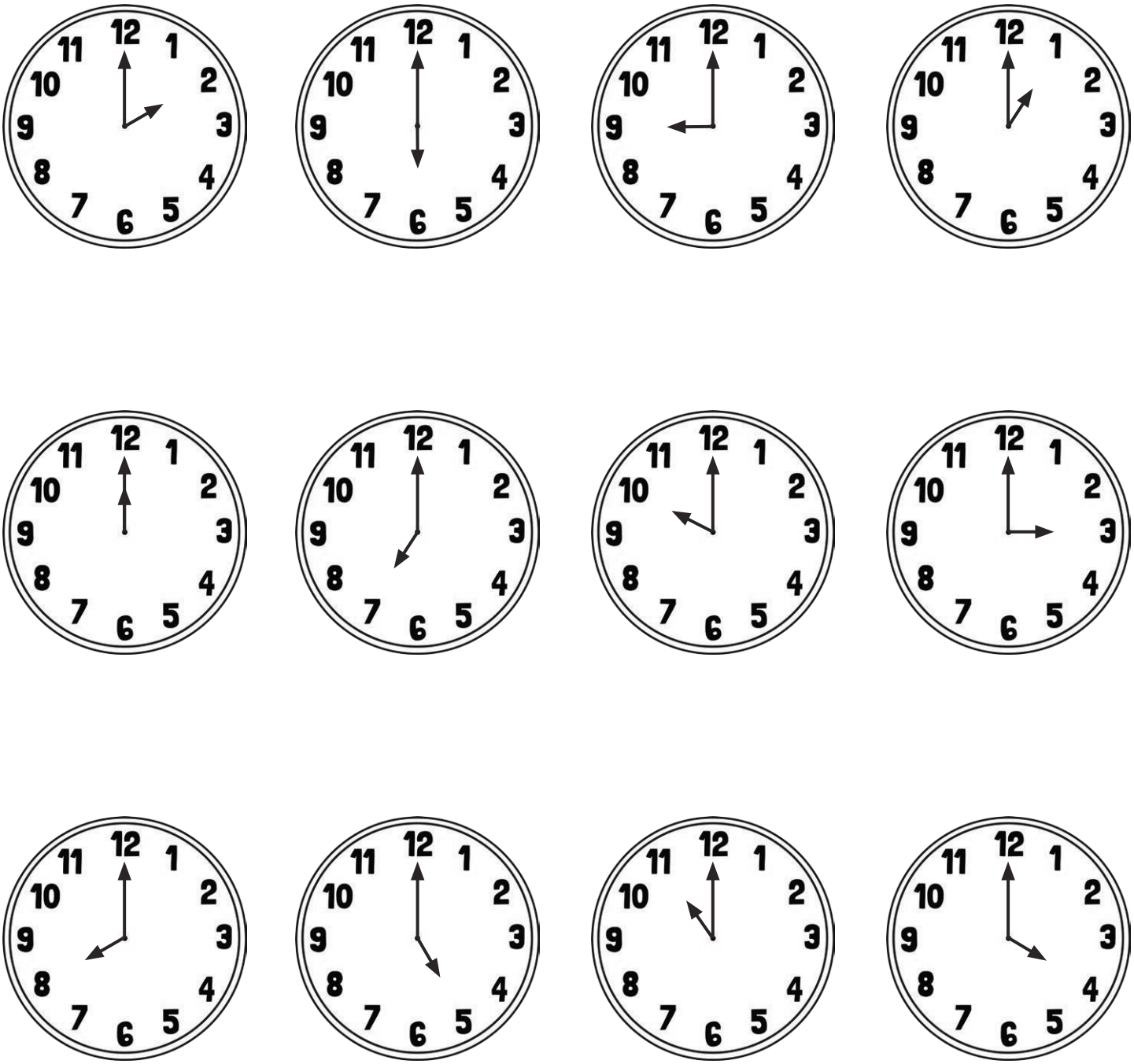

Write the time shown on each clock.

visit twinkl.com

Tell the Time: Drawing the Time

Draw the time on each clock.

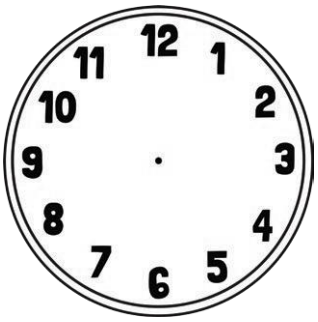

5o'clock

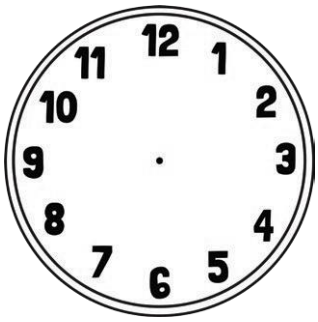

11o'clock

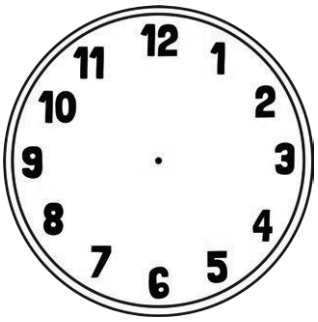

4o'clock

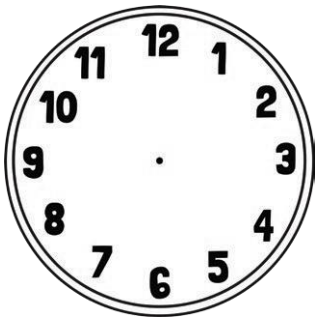

9o'clock

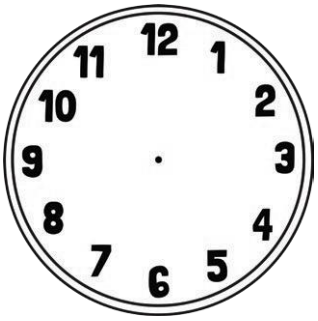

1o'clock

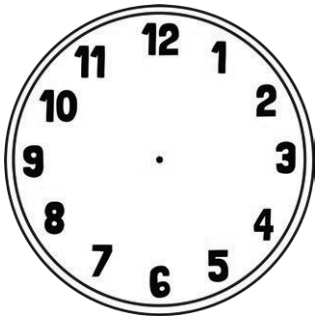

10o'clock

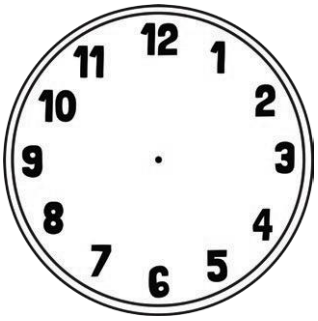

2o'clock

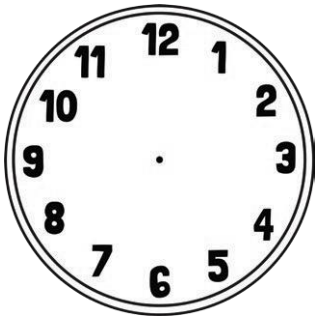

6o'clock

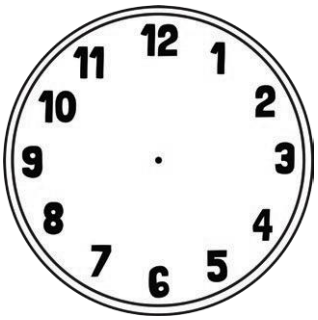

3o'clock

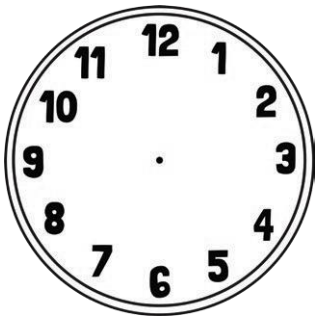

8o'clock

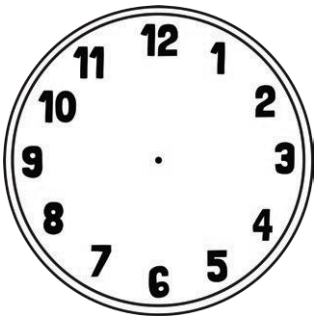

12o'clock

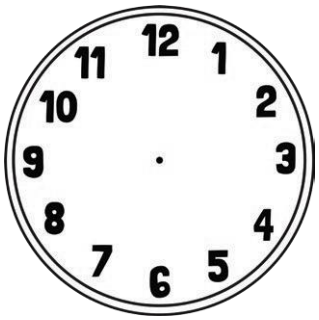

7o'clock

visit twinkl.com

Tell the Time: Writing the Time
Answers

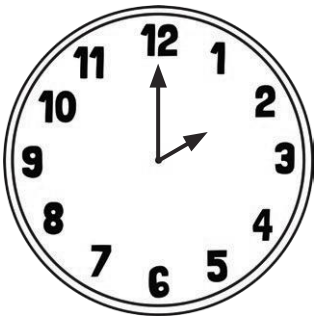

2o'clock

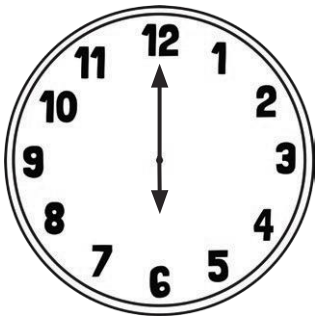

6o'clock

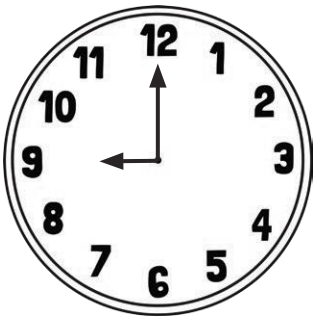

9o'clock

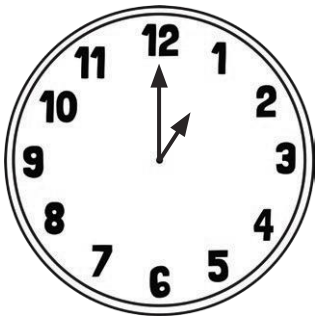

1o'clock

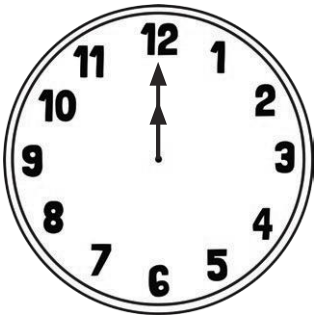

12o'clock

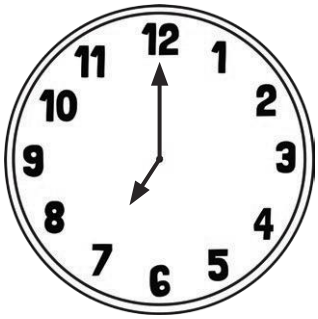

7o'clock

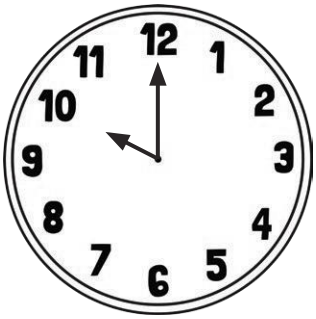

10o'clock

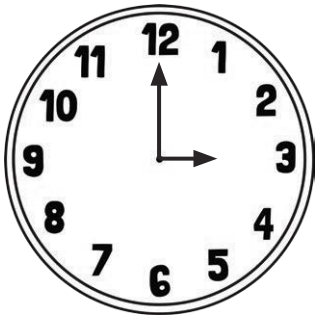

3o'clock

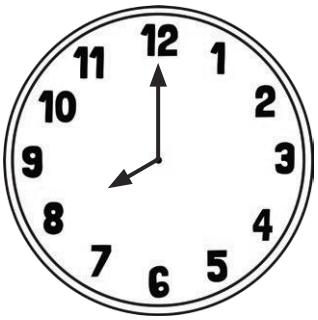

8o'clock

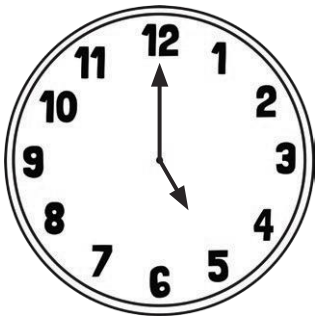

5o'clock

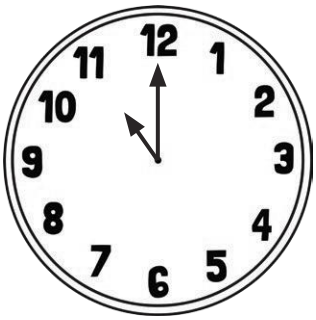

11o'clock

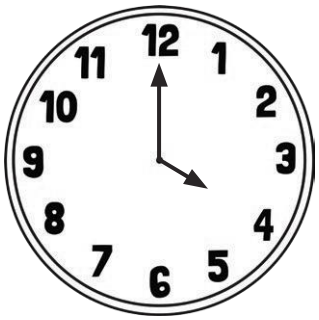

4o'clock

Tell the Time: Drawing the Time
Answers

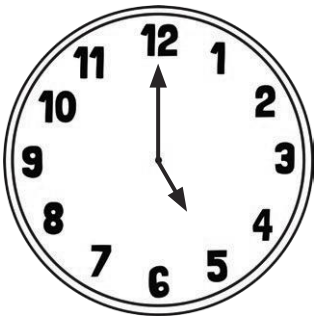

5o'clock

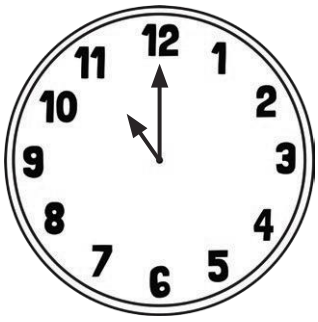

11o'clock

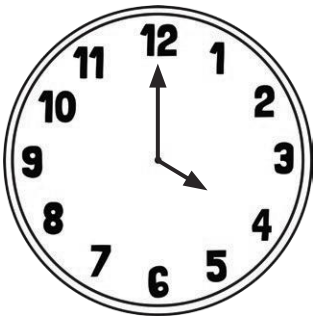

4o'clock

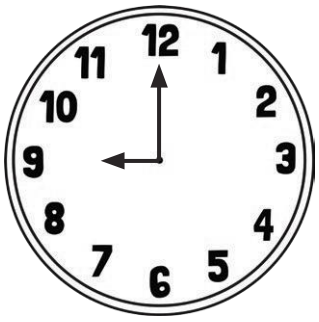

9o'clock

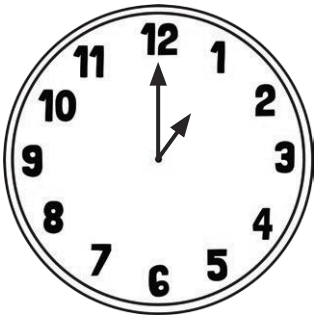

1o'clock

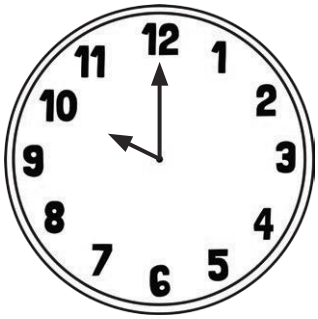

10o'clock

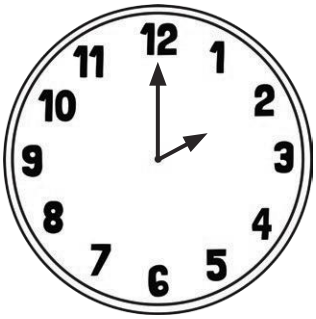

2o'clock

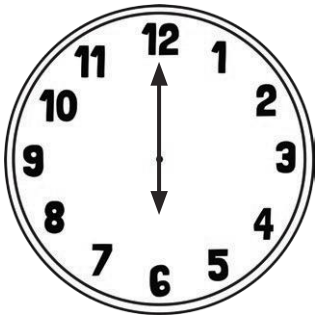

6o'clock

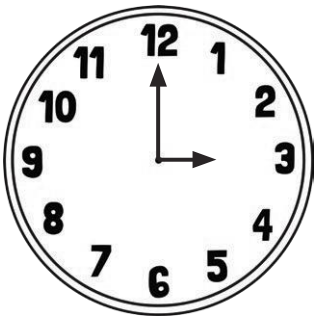

3o'clock

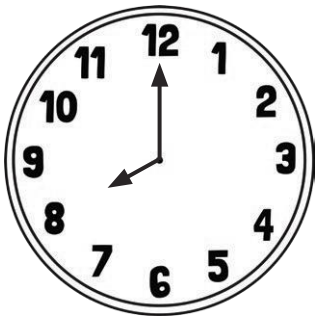

8o'clock

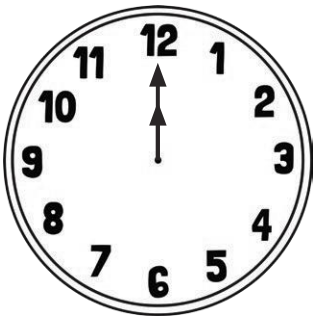

12o'clock

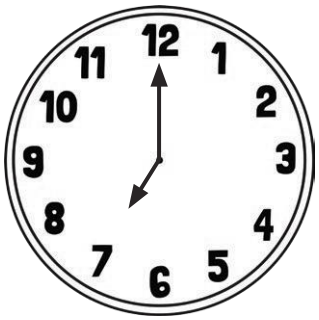

7o'clock