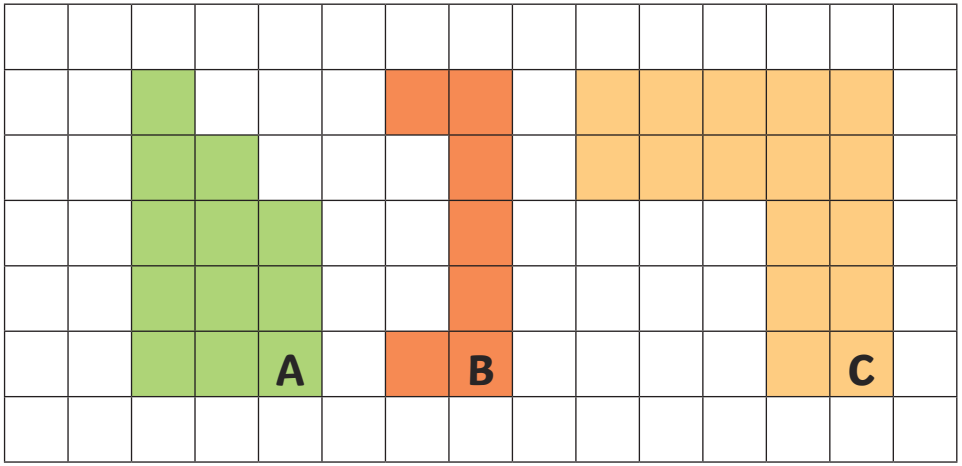

Find the perimeter of these shapes in centimetres. *not to scale

On centimetre squared paper, draw 3 rectilinear shapes with a perimeter of 22cm.

twinkl.com

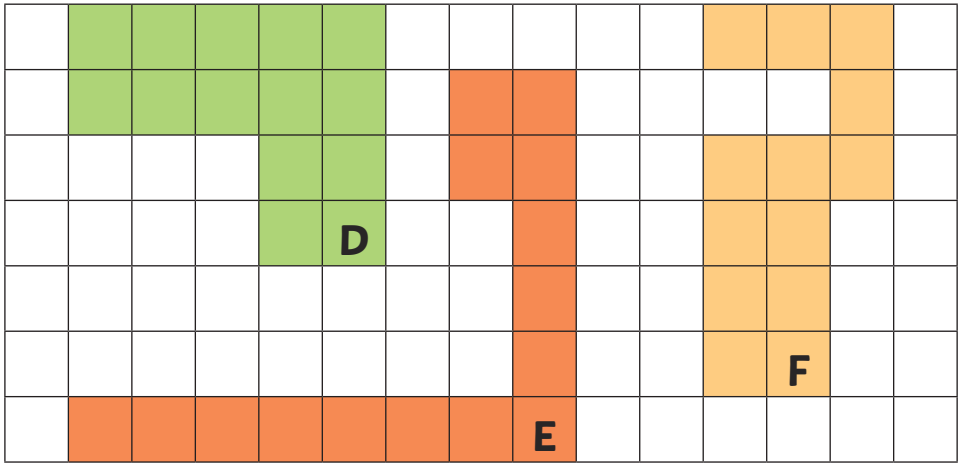

Find the perimeter of these shapes in centimetres. *not to scale

On centimetre squared paper, draw 3 rectilinear shapes with a perimeter of 14cm.

twinkl.com

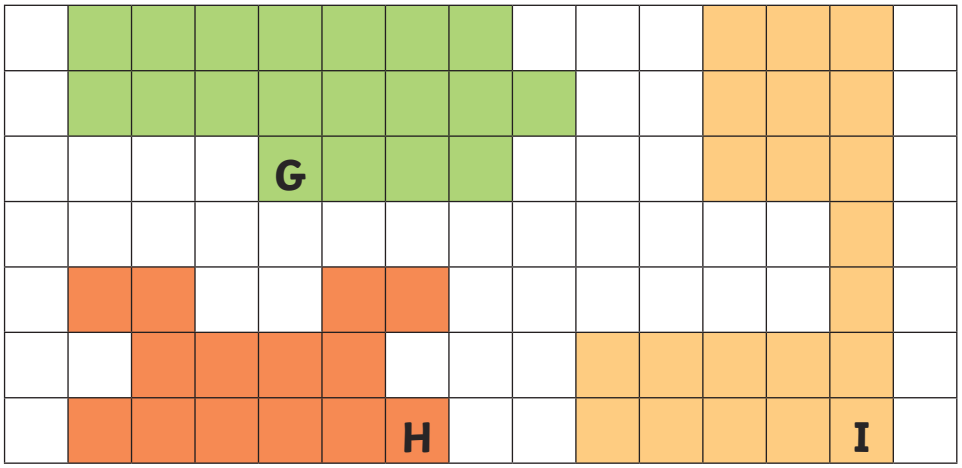

Find the perimeter of these shapes in centimetres. *not to scale

On centimetre squared paper, draw 3 rectilinear shapes with a perimeter of 8cm.

twinkl.com

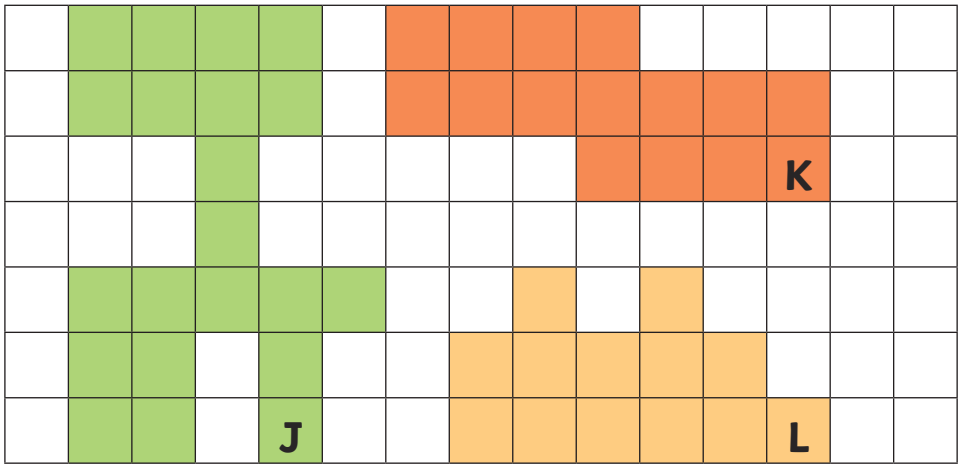

Find the perimeter of these shapes in centimetres. *not to scale

On centimetre squared paper, draw 3 rectilinear shapes with a perimeter of 26cm.

twinkl.com

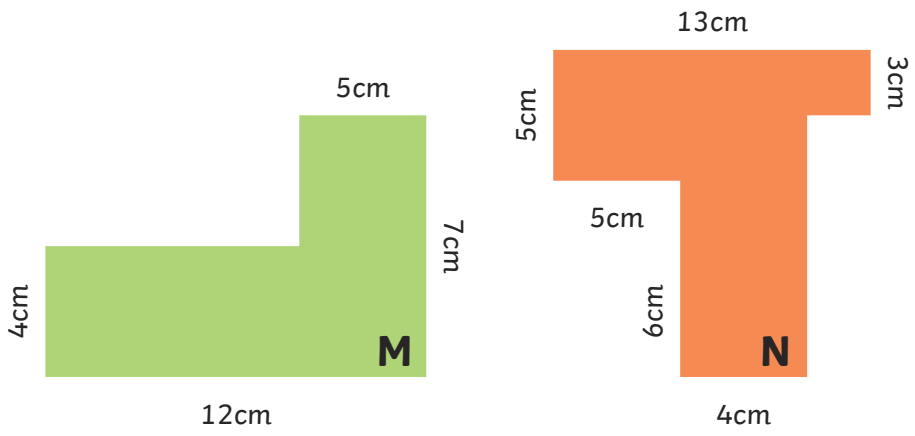

Find the perimeter of these shapes in centimetres. *not to scale

Draw a rectilinear shape with a perimeter of 38cm. Mark the length of each side.

twinkl.com

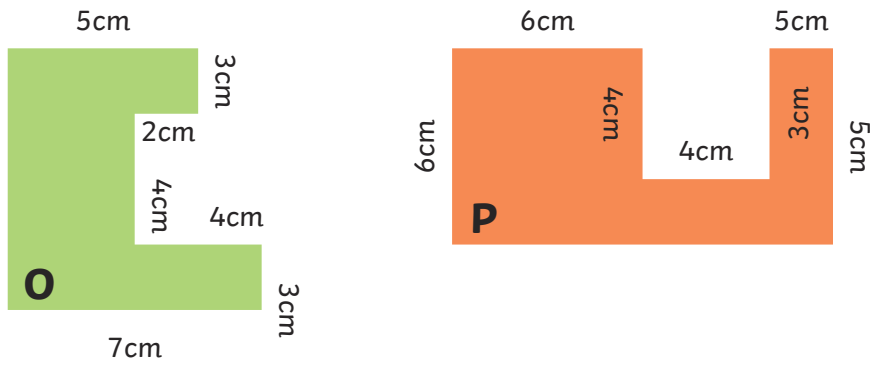

Find the perimeter of these shapes in centimetres. *not to scale

Draw a rectilinear shape with a perimeter of 48cm. Mark the length of each side.

twinkl.com

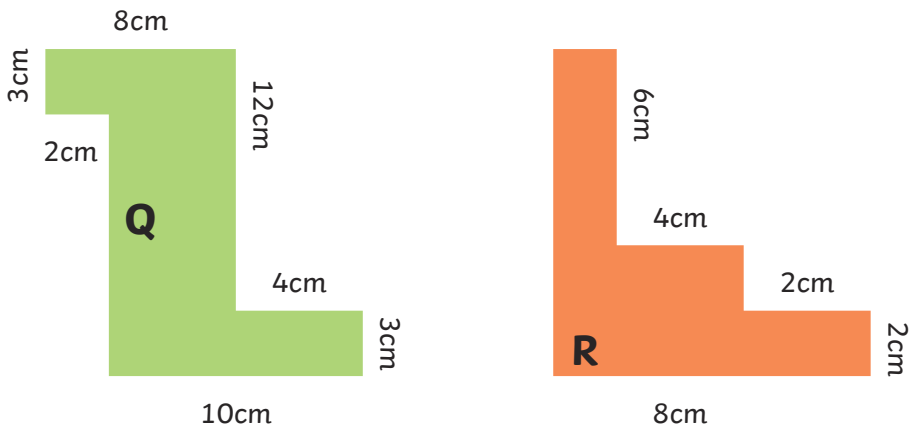

Find the perimeter of these shapes in centimetres. *not to scale

Draw a rectilinear shape with a perimeter of 56cm. Mark the length of each side.

twinkl.com

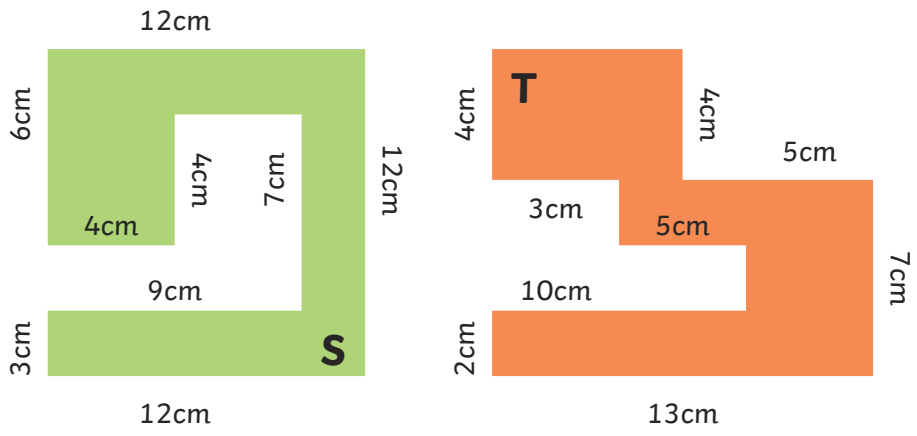

Find the perimeter of these shapes in centimetres. *not to scale

Draw a rectilinear shape with a perimeter of 76cm. Mark the length of each side.

twinkl.com

Answers

A	**16cm**	F	**22cm**	K	**20cm**	P	**48cm**
B	**16cm**	G	**22cm**	L	**20cm**	Q	**54cm**
C	**20cm**	H	**24cm**	M	**38cm**	R	**40cm**
D	**18cm**	I	**28cm**	N	**48cm**	S	**74cm**
E	**30cm**	J	**34cm**	O	**38cm**	T	**66cm**

twinkl.com