Year 1 Maths Activity Mat

④

Section 1

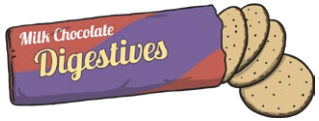

There are 20 biscuits in a packet.

Grace eats 5.

Sara eats 6.

How many are left in the packet?

Section 2

Match the numbers with their names:

12	sixteen
15	eight
8	twelve
16	fifteen

Section 5

Draw the coins you need to make 14p.

Section 6

Choose the correct symbol to complete the number sentence.

- × +

2 ☐ 5 = 7

8 ☐ 4 = 4

Section 3

Which would weigh more? Circle the heaviest.

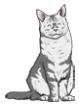 or 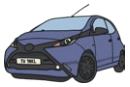

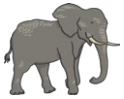 or 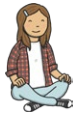

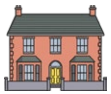 or 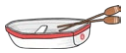

Section 4

20 → 10 less → ☐

50 → 10 less → ☐

80 → 10 less → ☐

30 → 10 less → ☐

Section 7

Draw a picture to show this:
1 + 9 = 10

Section 8

It's Mickey's birthday tomorrow. Today is Saturday. What day is Mickey's birthday?

twinkl.co.uk

Year 1 Maths Activity Mat: 4

Answers

Section 1

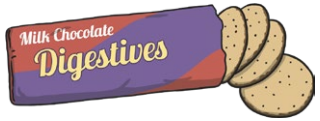

There are 20 biscuits in a packet.

Grace eats 5.

Sara eats 6.

How many are left in the packet?

9

Section 2

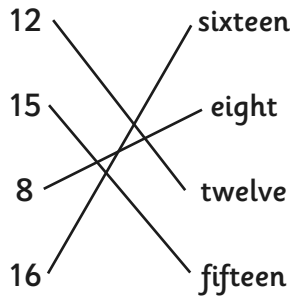

Match the numbers with their names:

Section 5

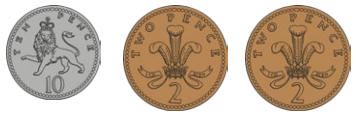

Draw the coins you need to make 14p.

Accept any combination of coins that totals 14p.

For example:

Section 6

Choose the correct symbol to complete the number sentence.

- × +

2 [**+**] 5 = 7

8 [**-**] 4 = 4

Section 3

Which would weigh more? Circle the heaviest.

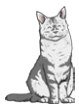 or 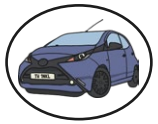

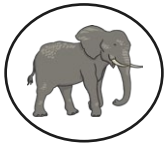 or 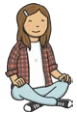

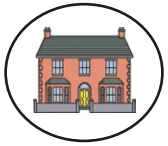 or 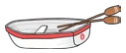

Section 4

20	→	10 less	→	**10**
50	→	10 less	→	**40**
80	→	10 less	→	**70**
30	→	10 less	→	**20**

Section 7

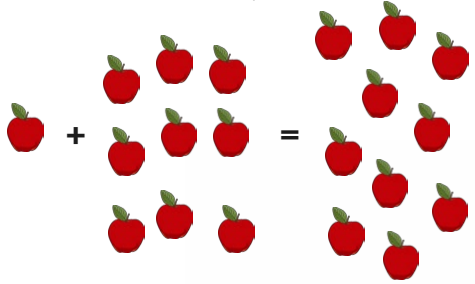

Draw a picture to show this:
1 + 9 = 10

Any picture that shows the calculation, such as:

Section 8

It's Mickey's birthday tomorrow. Today is Saturday. What day is Mickey's birthday?

Sunday

twinkl.co.uk

Year 1 Maths Activity Mat

④

Section 1

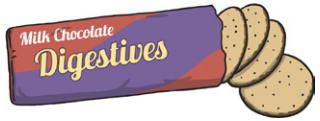

There are 24 in a packet.

Grace eats 5.

Sara eats 6.

How many are left in the packet?

Section 2

Match the numbers with their names:

26	eighteen
15	thirty-one
31	twenty-six
18	fifteen

Section 5

Draw the coins you need to make £1.25.

Section 6

Choose the correct symbol to complete the number sentence.

- x +

12 ☐ 15 = 27

2 ☐ 4 = 8

Section 3

Which would weigh more? Circle the heaviest.

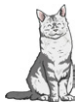 or 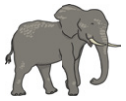

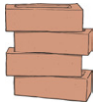 or 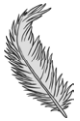

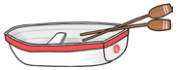 or 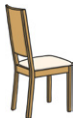

Section 4

30 → 10 less → ☐

55 → 10 less → ☐

83 → 10 less → ☐

32 → 10 less → ☐

Section 7

Draw a picture to show this:
10 - 7 = 3

Section 8

It's Mickey's birthday in 2 days' time. Today is Saturday. What day is Mickey's birthday?

twinkl.co.uk

Year 1 Maths Activity Mat: 4

Answers

Section 1

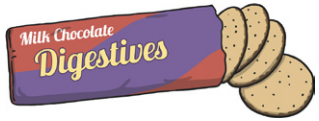

There are 24 in a packet.

Grace eats 5.

Sara eats 6.

How many are left in the packet?

13

Section 2

Match the numbers with their names:

26 — twenty-six

15 — fifteen

31 — thirty-one

18 — eighteen

Section 5

Draw the coins you need to make £1.25.

Accept any combination of coins that totals £1.25

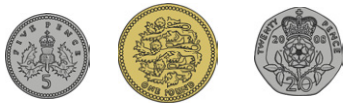

For example:

Section 6

Choose the correct symbol to complete the number sentence.

- x +

12 **+** 15 = 27

2 **x** 4 = 8

Section 3

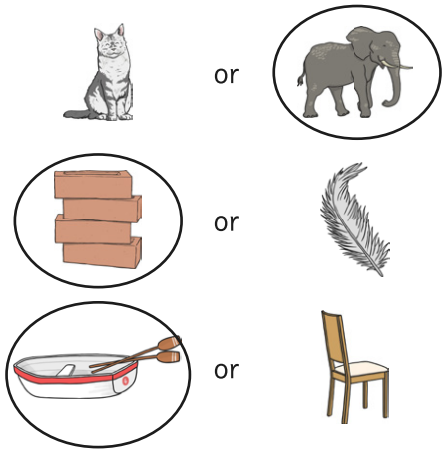

Which would weigh more? Circle the heaviest.

Section 4

30 → 10 less → **20**

55 → 10 less → **45**

83 → 10 less → **73**

32 → 10 less → **22**

Section 7

Draw a picture to show this:
10 - 7 = 3

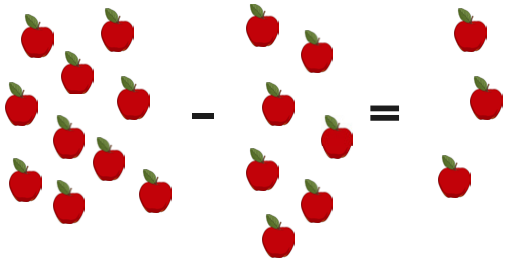

Any picture that shows the calculation, such as:

Section 8

It's Mickey's birthday in 2 days' time. Today is Saturday. What day is Mickey's birthday?

Monday

twinkl.co.uk

Year 1 Maths Activity Mat

④

Section 1

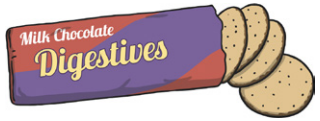

There are 30 biscuits in a packet.

Grace eats 5.

Sara eats 6.

How many are left in the packet?

Section 2

Match the numbers with their names:

49	thirty-eight
71	ninety-nine
38	seventy-one
99	forty-nine

Section 5

Draw the coins you need to make £1.70.

Section 6

Choose the correct symbol to complete the number sentence.

- x +

12 ☐ 5 = 60

8 ☐ 4 = 4

Section 3

Which would weigh more? Circle the heaviest.

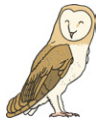

or

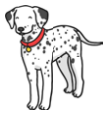

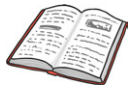

or

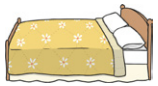

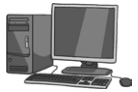

or

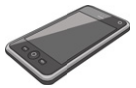

Section 4

67 → 10 less → ☐

33 → 10 less → ☐

81 → 10 less → ☐

94 → 10 less → ☐

Section 7

Draw a picture to show this:
2 x 7 = 14

Section 8

It was Mickey's birthday 4 days ago. Today is Saturday. What day was Mickey's birthday?

twinkl.co.uk

Year 1 Maths Activity Mat: 4

Answers

Section 1

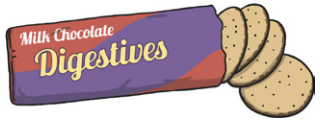

There are 30 biscuits in a packet.

Grace eats 5.

Sara eats 6.

How many are left in the packet?

19

Section 2

Match the numbers with their names:

49	thirty-eight
71	ninety-nine
38	seventy-one
99	forty-nine

Section 5

Draw the coins you need to make £1.70.

Accept any combination of coins that totals £1.70

For example:

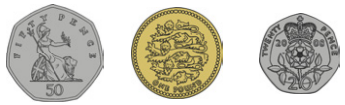

Section 6

Choose the correct symbol to complete the number sentence.

- x +

12 [**x**] 5 = 60

8 [**-**] 4 = 4

Section 3

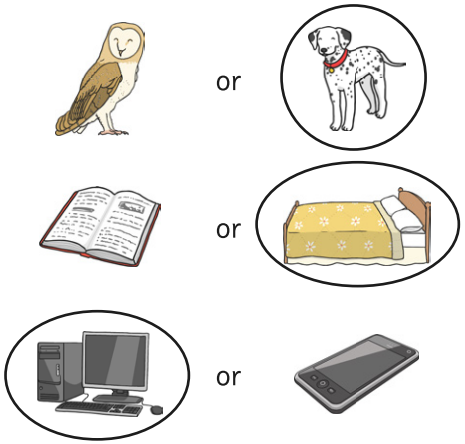

Which would weigh more? Circle the heaviest.

Section 4

67 → 10 less → **57**

33 → 10 less → **23**

81 → 10 less → **71**

94 → 10 less → **84**

Section 7

Draw a picture to show this:
2 x 7 = 14

Any picture that shows the calculation, such as:

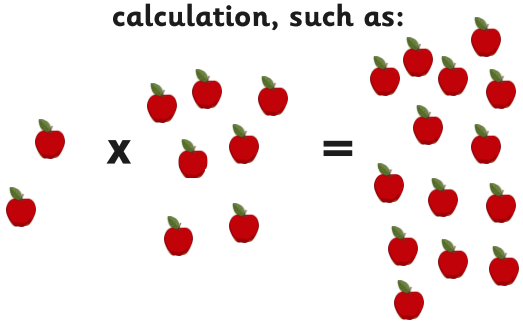

Section 8

It was Mickey's birthday 4 days ago. Today is Saturday. What day was Mickey's birthday?

Tuesday

twinkl.co.uk