Direction: Quarter, Half, Three-Quarter and Full Turns

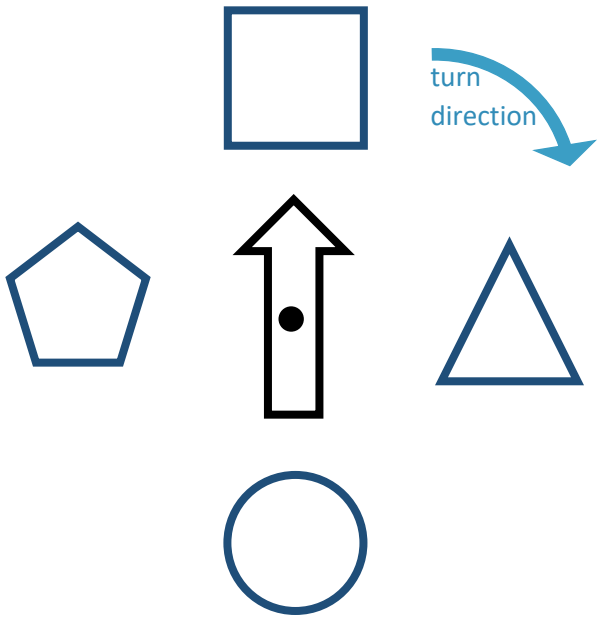

Which shape would the arrow be facing if it completed a:

a) half turn?

b) quarter turn?

c) full turn?

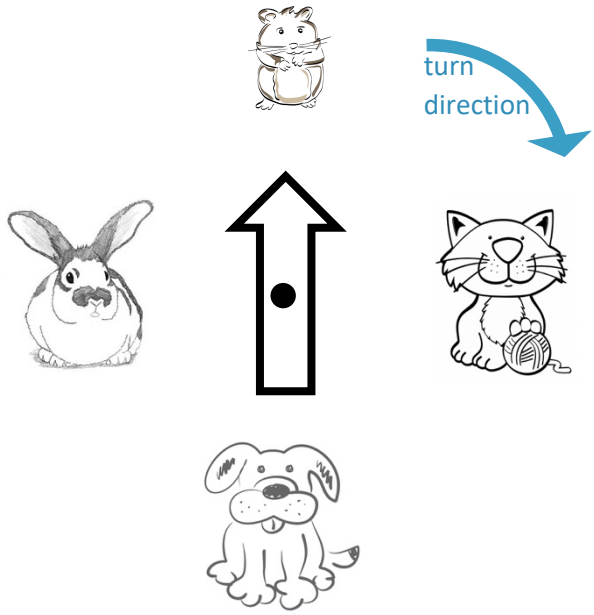

Which animal would the arrow be facing if it completed a:

a) full turn?

b) three-quarter turn?

c) quarter turn?