1 Less 1 More

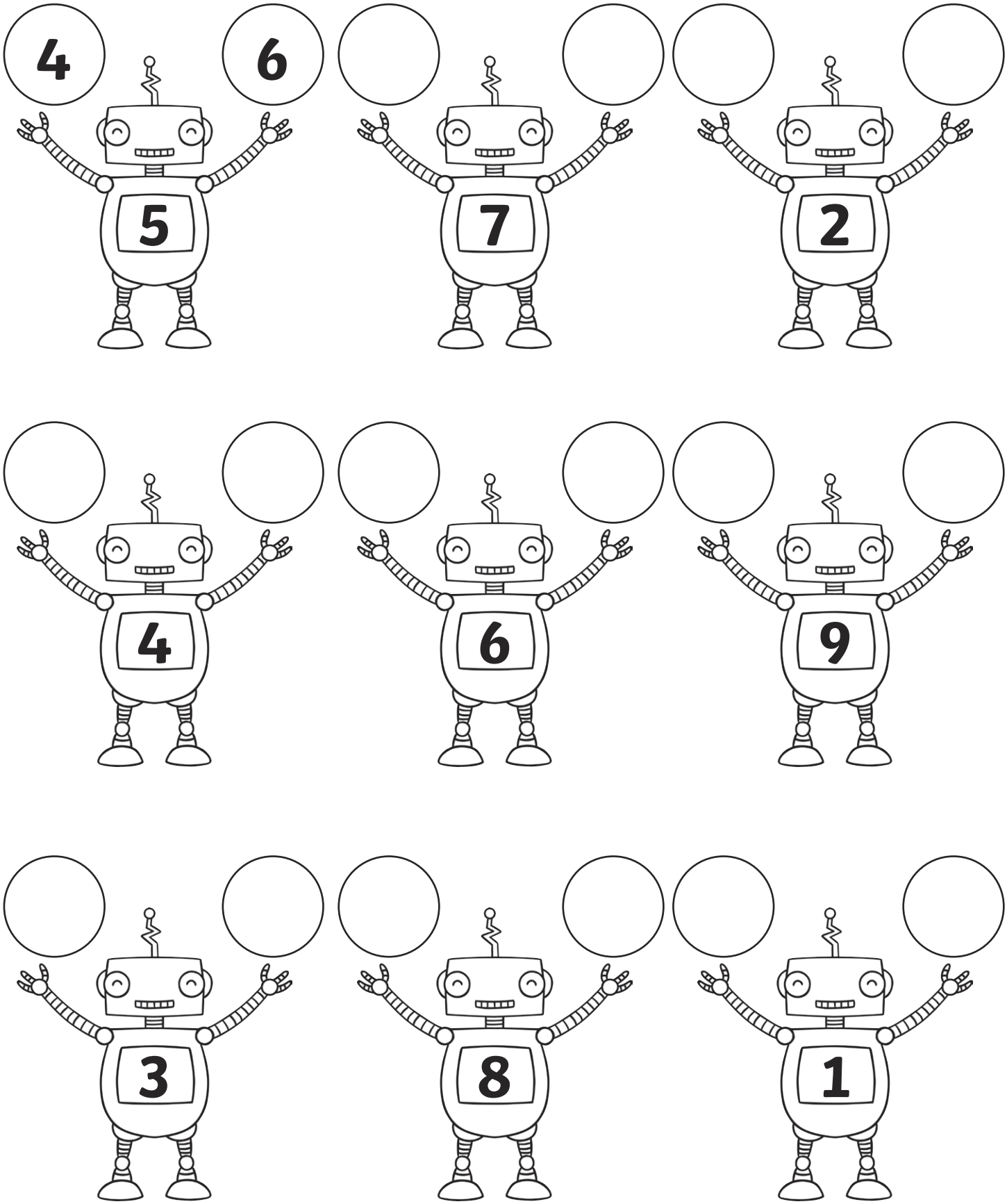

Can you find 1 less and 1 more than the number shown?

1 Less 1 More **Answers**

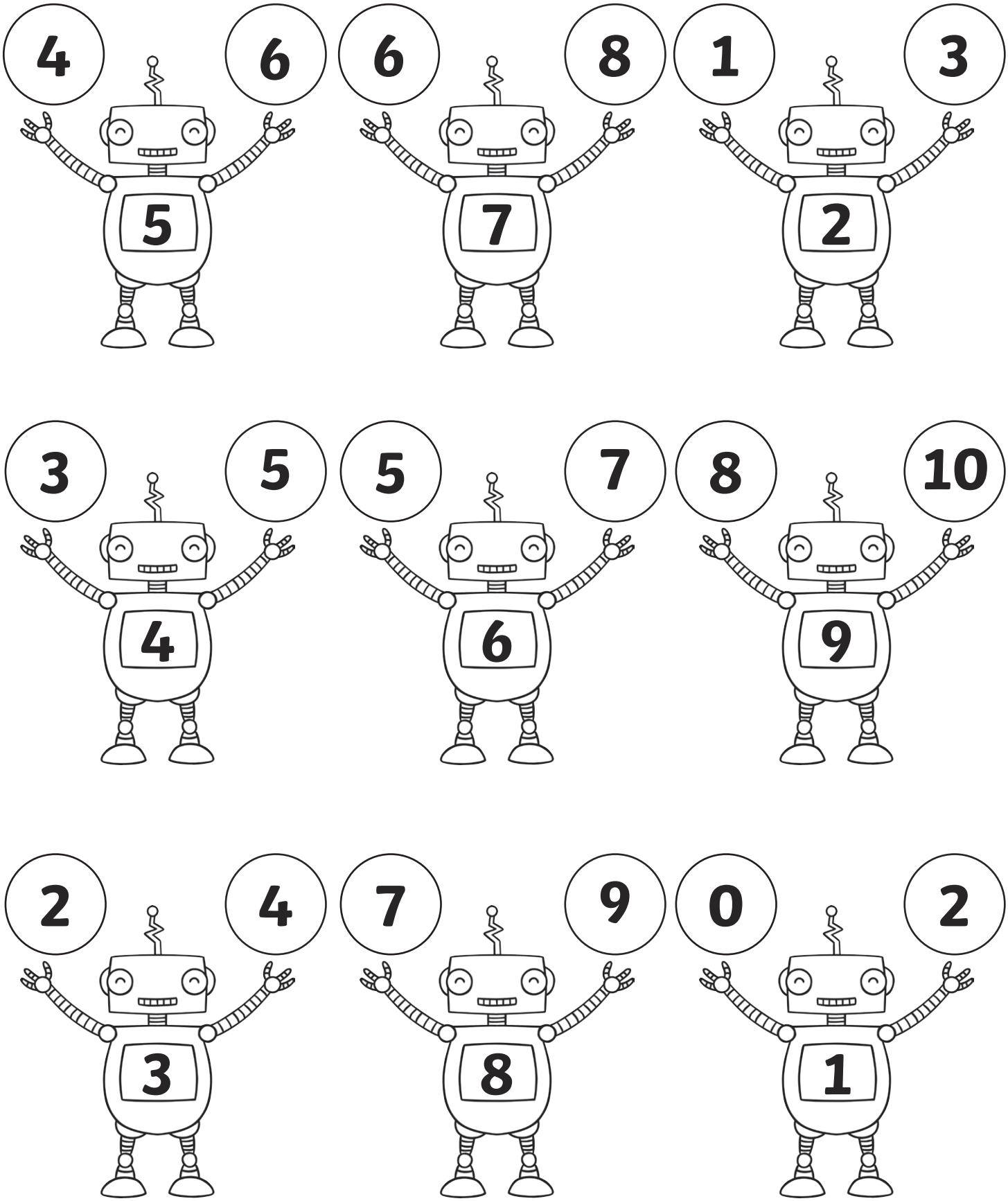